Name Date

WHO HAS LEAST? SHEET 3

1)

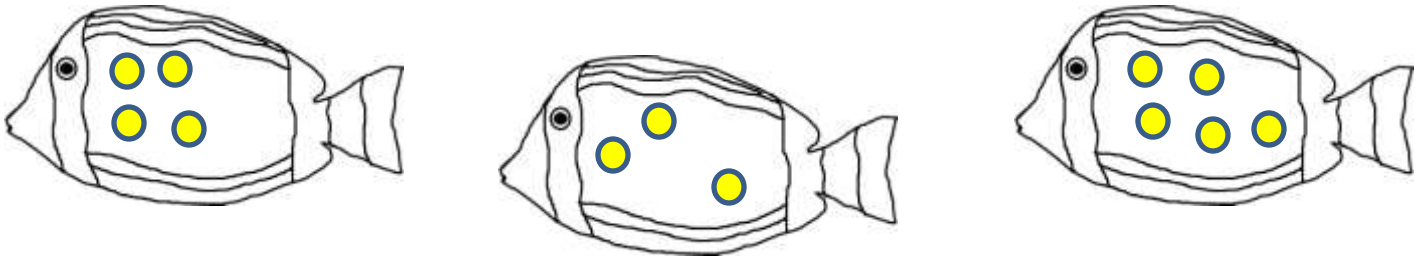

Shade the fish with the **least** spots red.

2) Circle the **smallest** number.

3 2 5 4

3)

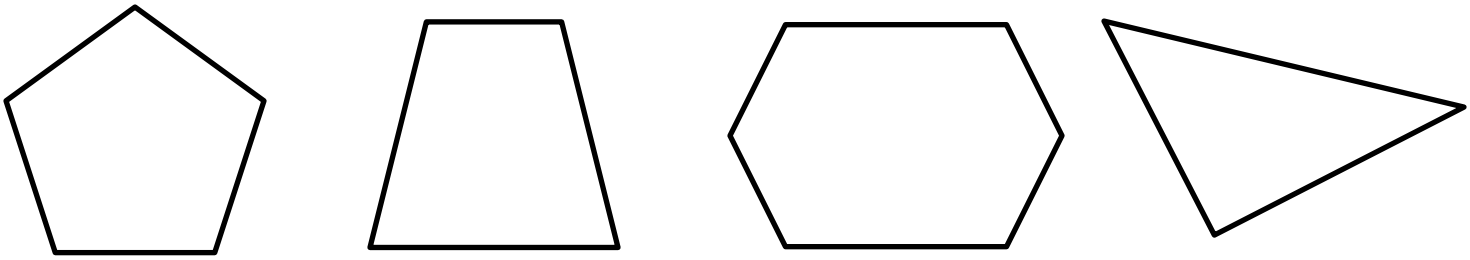

Shade the shape with the **least** sides yellow.

4)

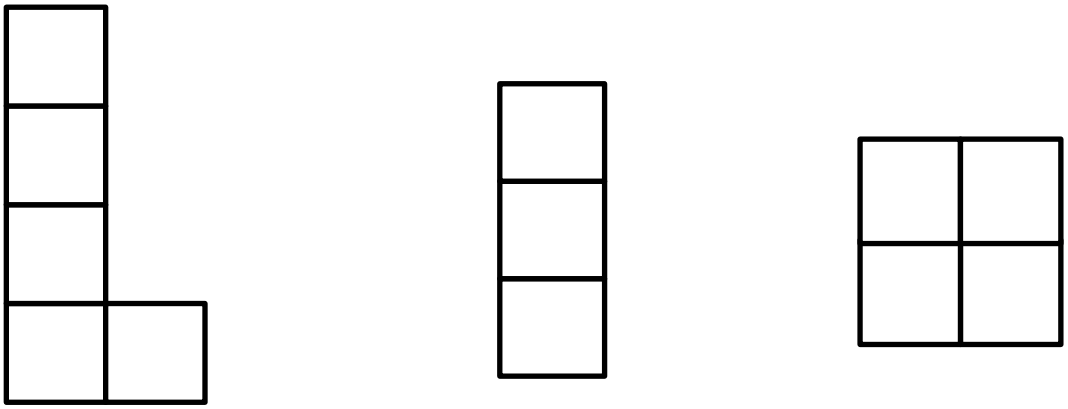

Circle the tower with the **least** cubes.

Free Math Sheets, Math Games and Math Help
MATH-SALAMANDERS.COM

Name Date

WHO HAS LEAST? SHEET 3 ANSWERS

1)

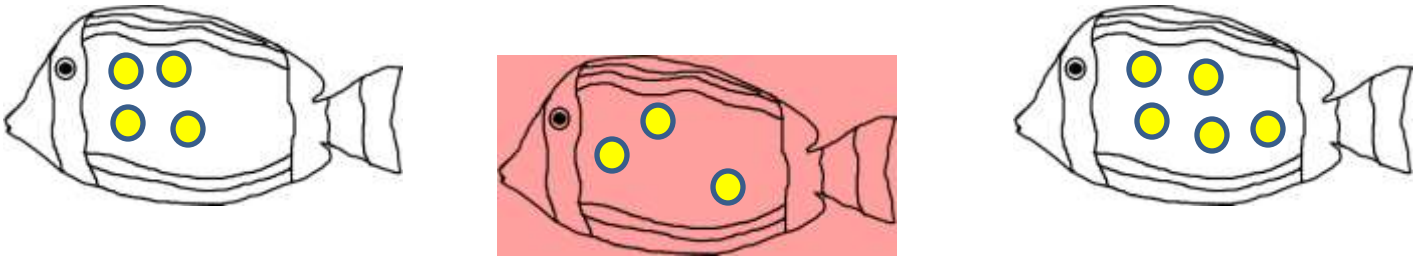

Shade the fish with the **least** spots red.

2) Circle the **smallest** number.

3 2 5 4

3)

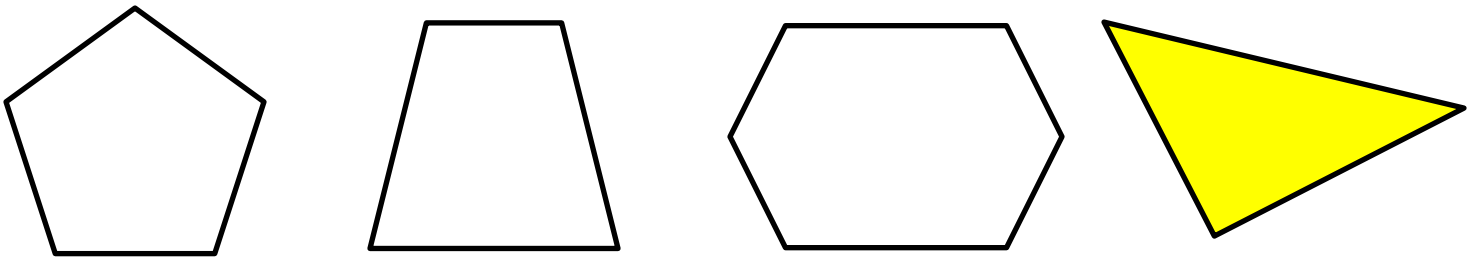

Shade the shape with the **least** sides yellow.

4)

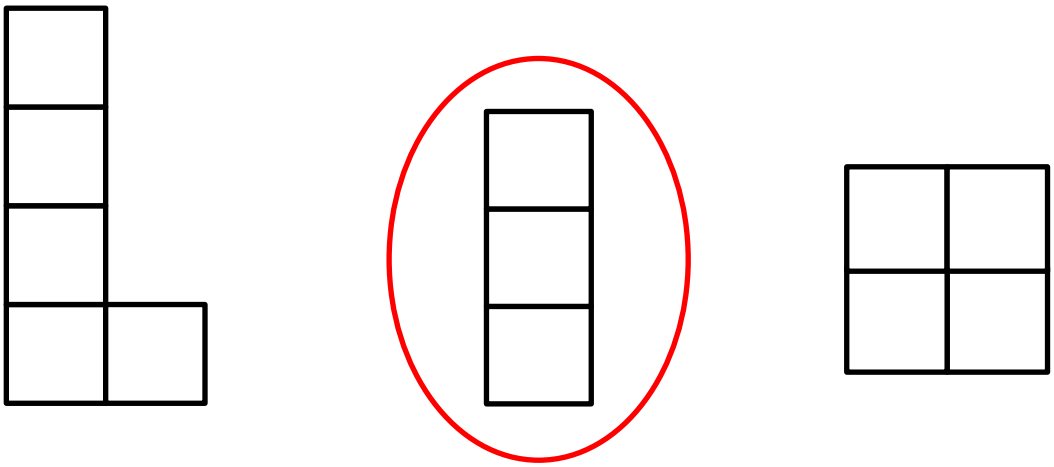

Circle the tower with the **least** cubes.

Free Math Sheets, Math Games and Math Help
MATH-SALAMANDERS.COM