Name Date

WHO HAS MOST? SHEET 2

1)

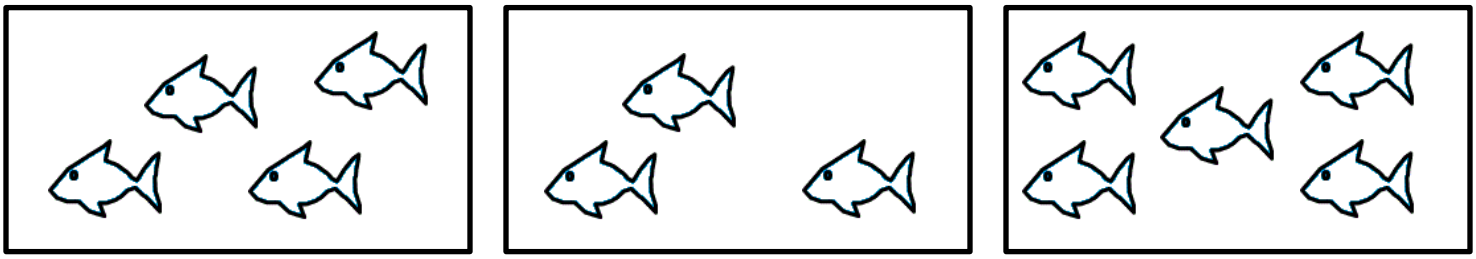

Shade the tank with the **most** fish blue.

2) Circle the **biggest** number.

3 4 2 5

3)

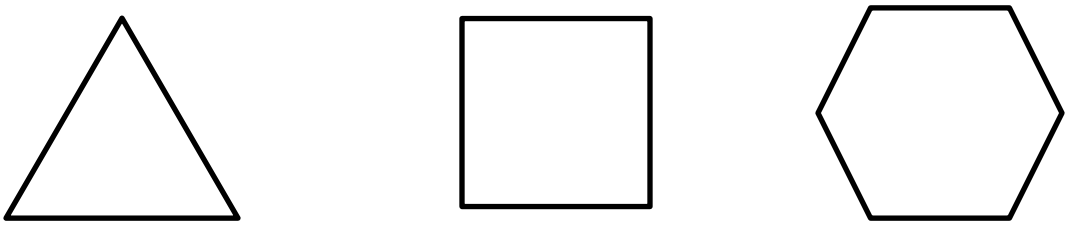

Shade the shape with the **most** sides yellow.

4)

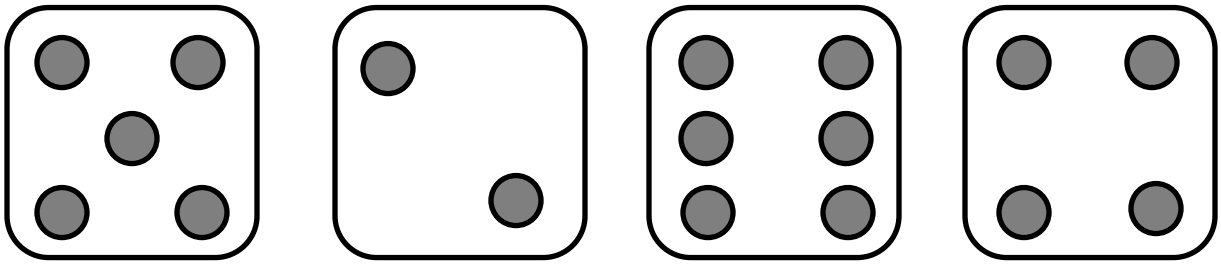

Shade the dice with the **biggest** number red.

Free Math Sheets, Math Games and Math Help
MATH-SALAMANDERS.COM

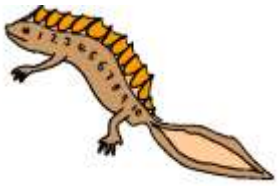

Name Date

WHO HAS MOST? SHEET 2 ANSWERS

1)

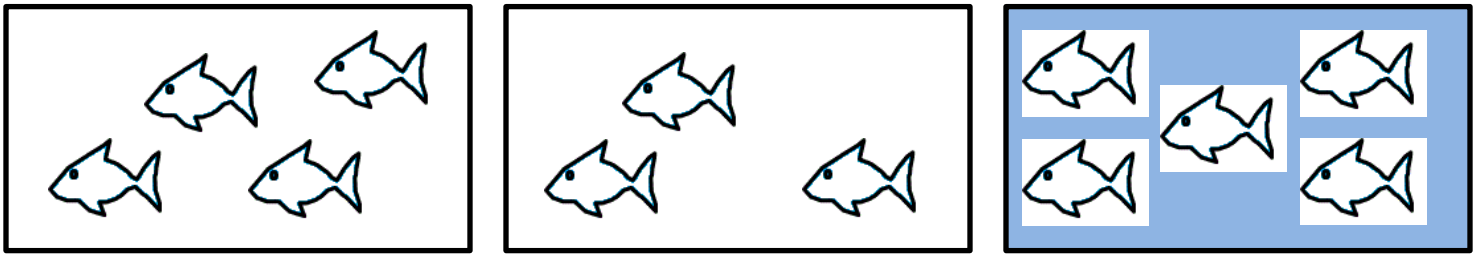

Shade the tank with the **most** fish blue.

2) Circle the **biggest** number.

3 4 2 5

3)

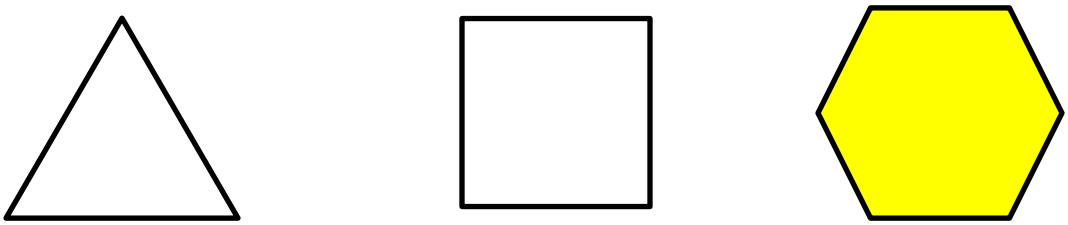

Shade the shape with the **most** sides yellow.

4)

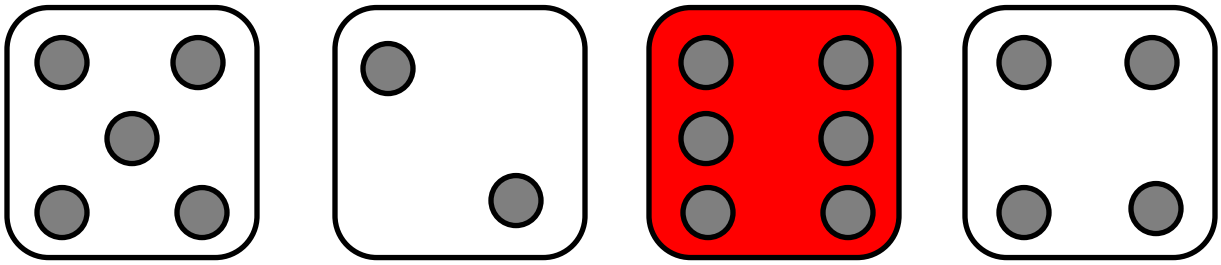

Shade the dice with the **biggest** number red.

Free Math Sheets, Math Games and Math Help
MATH-SALAMANDERS.COM