Name Date

WHO HAS MOST? SHEET 3

1)

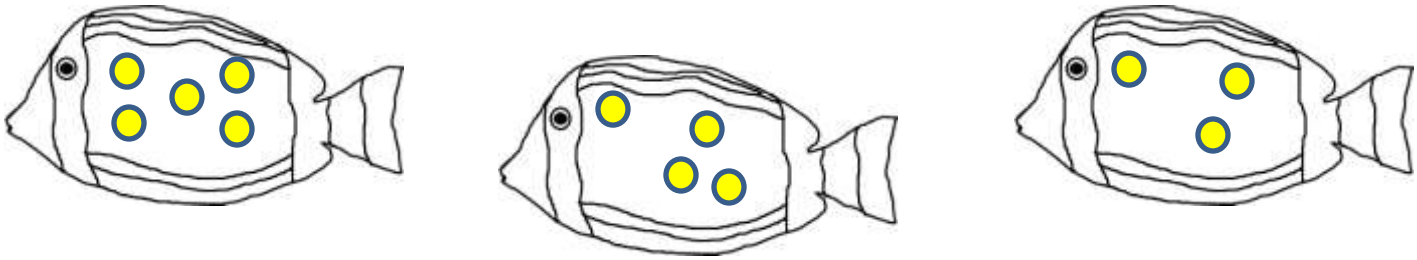

Shade the fish with the **most** spots red.

2) Circle the **biggest** number.

5 2 4 3

3)

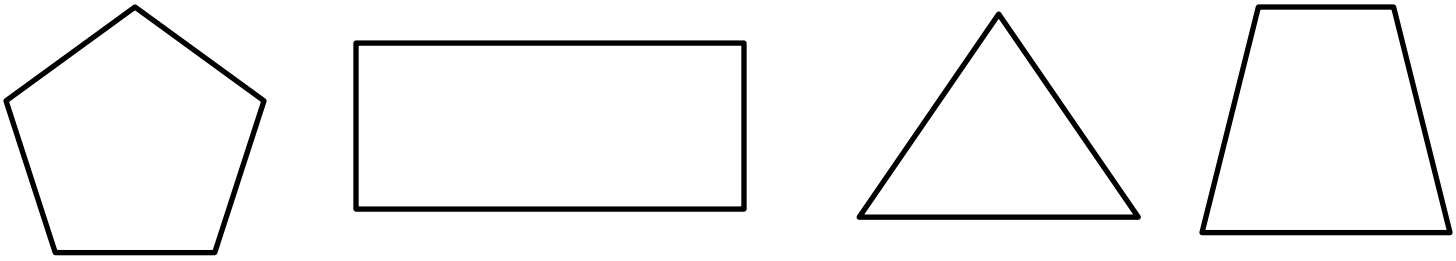

Shade the shape with the **most** sides yellow.

4)

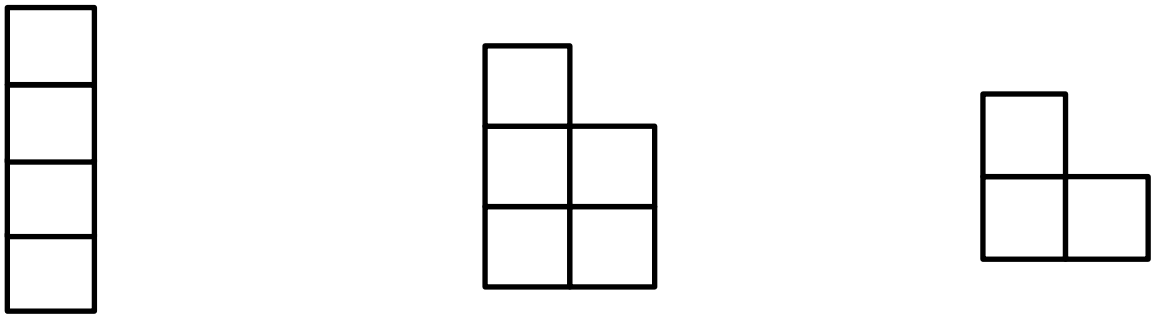

Circle the tower with the **most** cubes.

Free Math Sheets, Math Games and Math Help
MATH-SALAMANDERS.COM

Name Date

WHO HAS MOST? SHEET 3 ANSWERS

1)

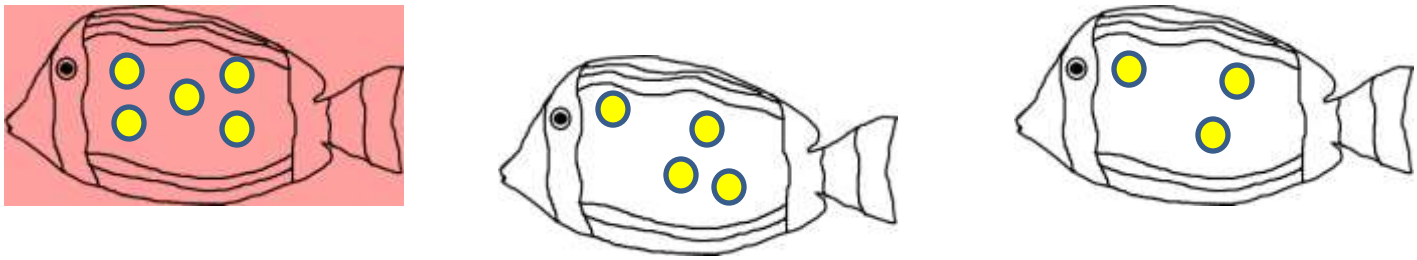

Shade the fish with the **most** spots red.

2) Circle the **biggest** number.

5 2 4 3

3)

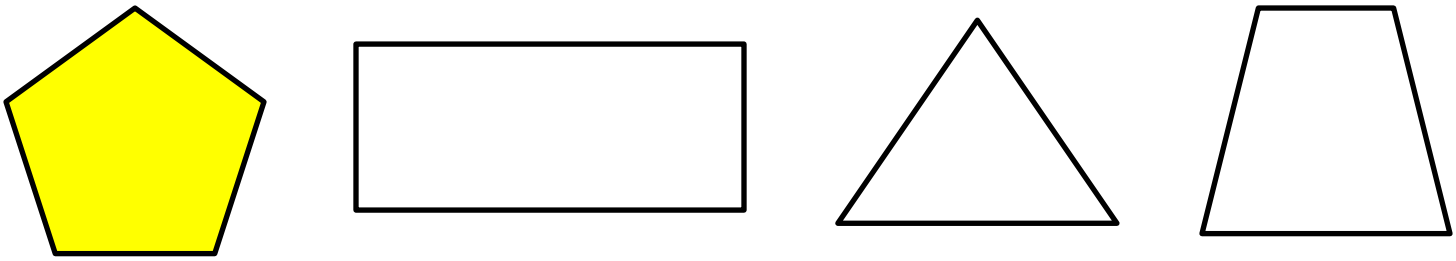

Shade the shape with the **most** sides yellow.

4)

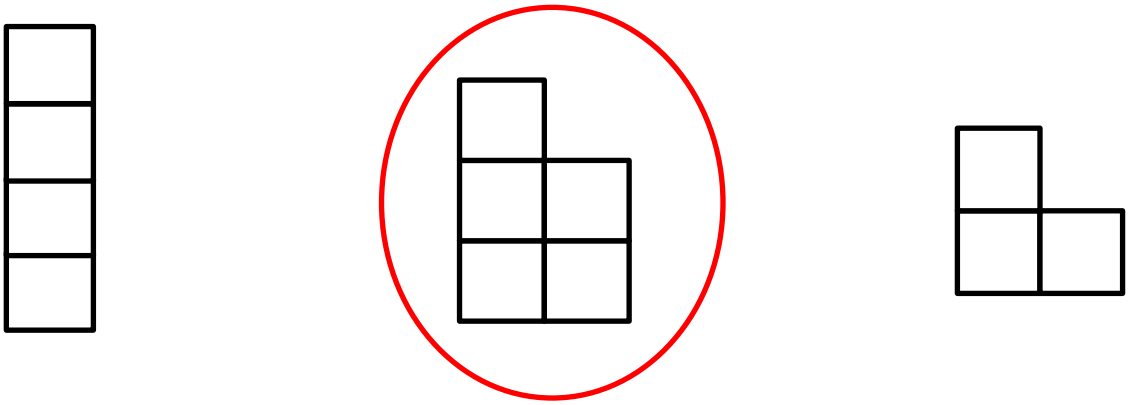

Circle the tower with the **most** cubes.

Free Math Sheets, Math Games and Math Help
MATH-SALAMANDERS.COM