Name Date

# WHICH HAS MOST? SHEET 1

Circle the group with the most.

| | | |
|---|---|---|
| Example | 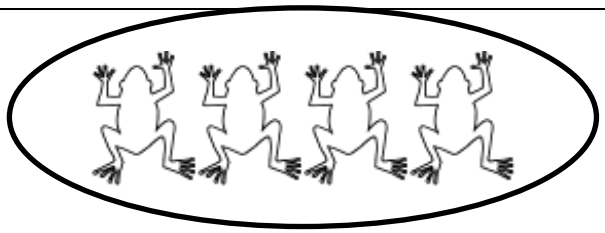 | 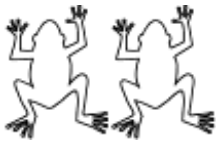 |
| 1) | 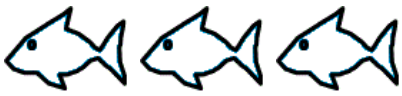 | 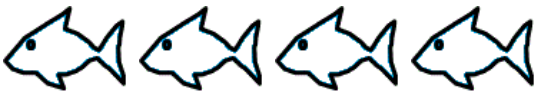 |
| 2) | 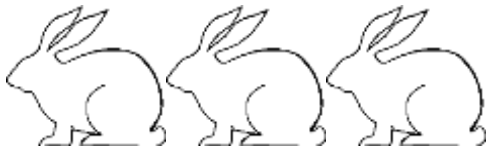 | 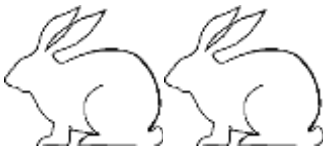 |
| 3) | 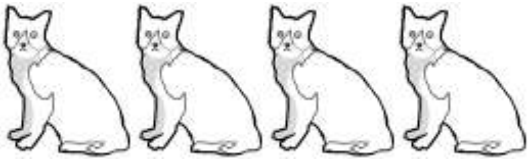 | 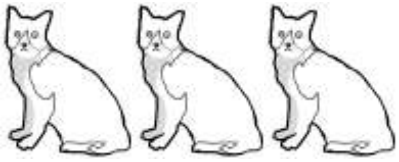 |
| 4) | 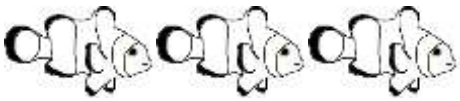 | 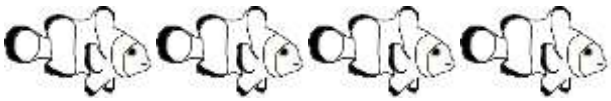 |
| 5) | 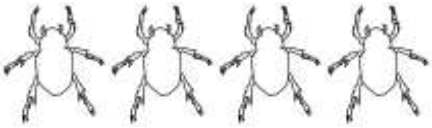 | 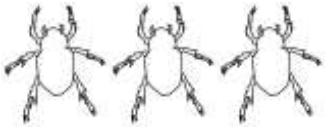 |

Name Date

# WHICH HAS MOST? SHEET 1 ANSWERS

Circle the group with the most.

| | | |
|---|---|---|
| Example | 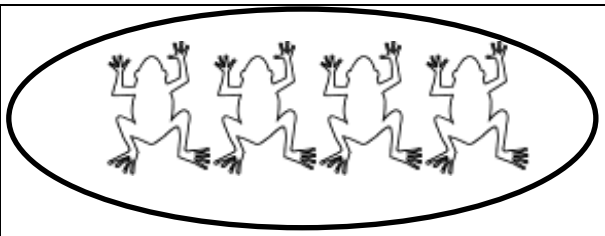 | 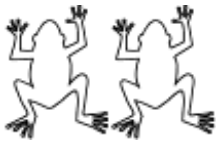 |
| 1) | 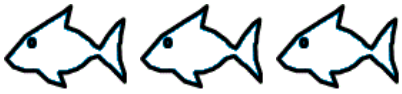 | 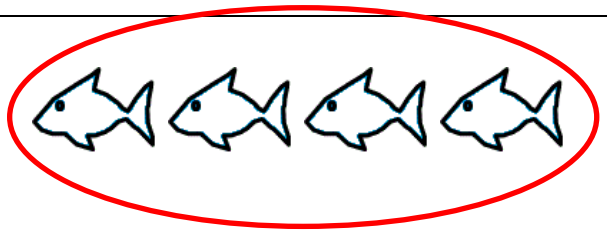 |
| 2) | 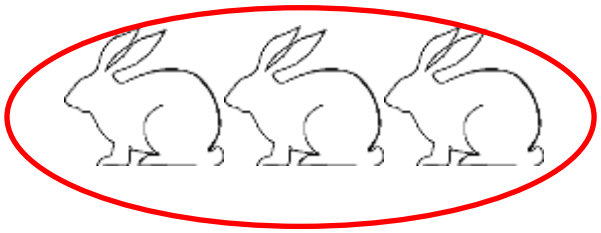 | 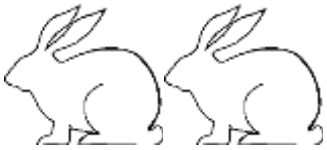 |
| 3) | 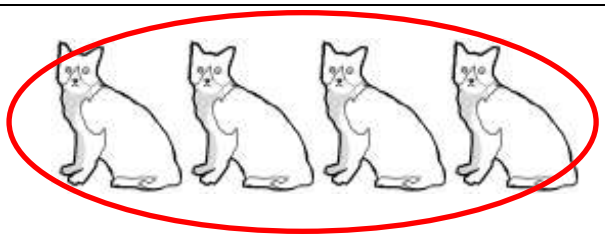 | 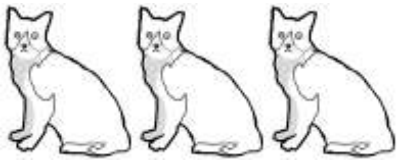 |
| 4) | 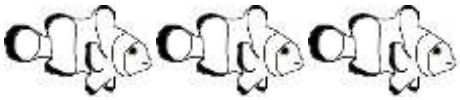 | 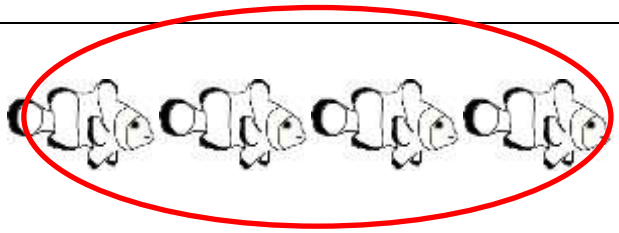 |
| 5) | 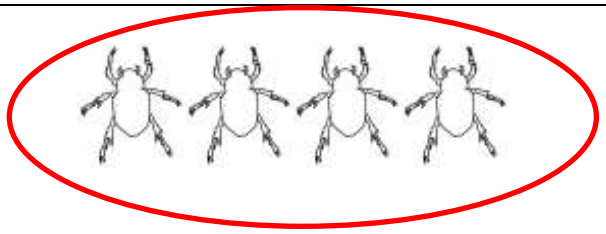 | 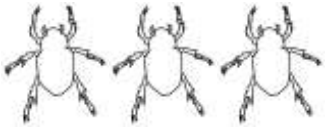 |

Free Math sheets, Math games and Math help
MATH-SALAMANDERS.COM