Name Date

WHICH HAS MOST? SHEET 2

Circle the group with the most.

1)	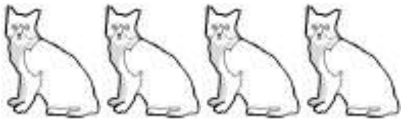	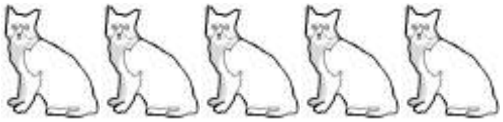
2)	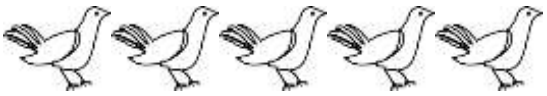	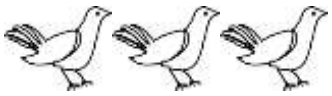
3)	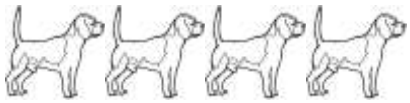	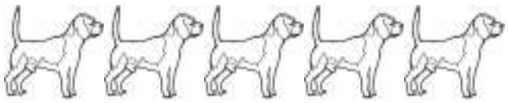
4)	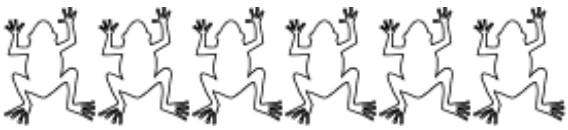	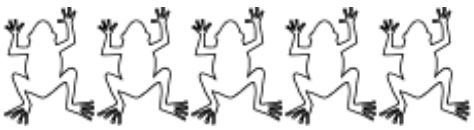
5)	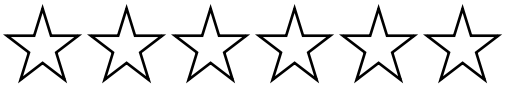	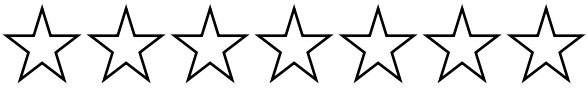
6)	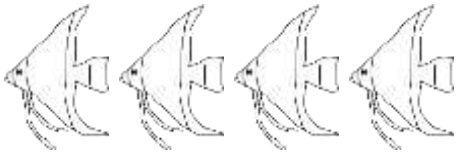	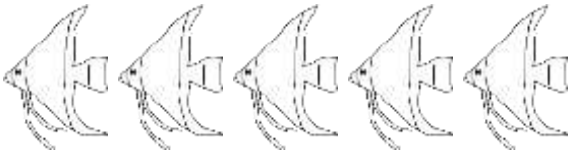

Free Math sheets, Math games and Math help
MATH-SALAMANDERS.COM

Name Date

WHICH HAS MOST? SHEET 2 ANSWERS

1)	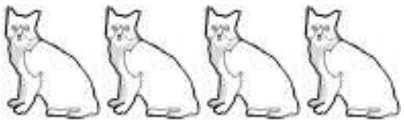	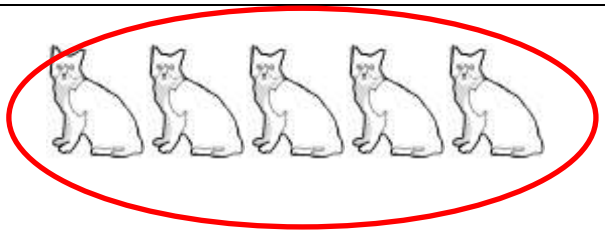
2)	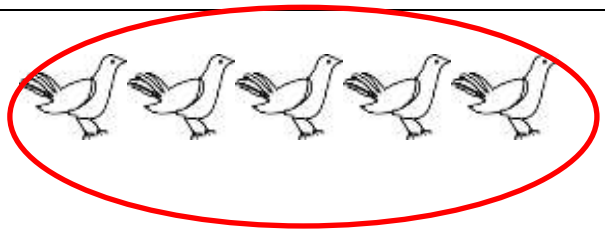	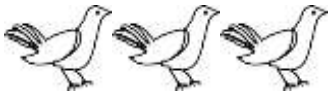
3)	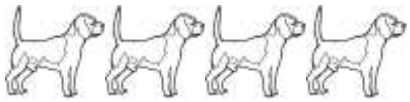	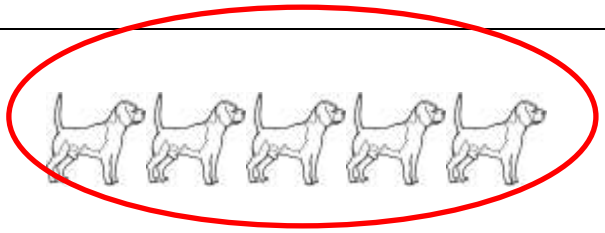
4)	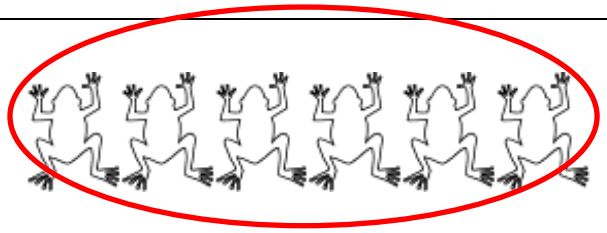	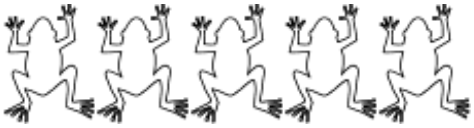
5)	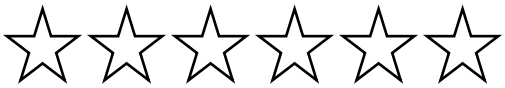	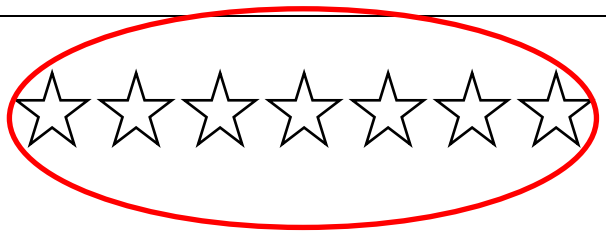
6)	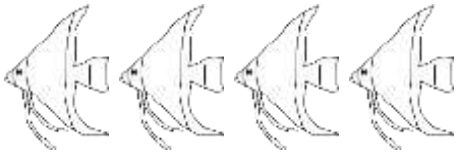	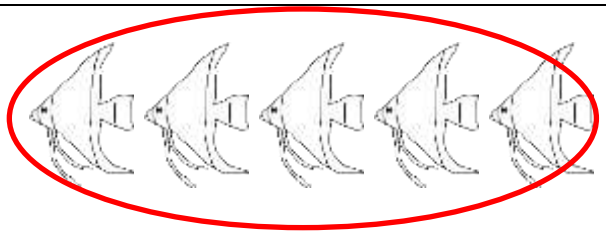