Name Date

COUNTING TENS AND ONES TO 20 SHEET 1

Write down the number of cubes in each box.

Remember to count the TENS first, then the ONES.

1) 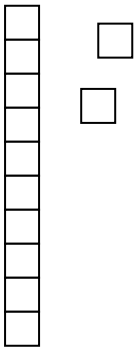	2) 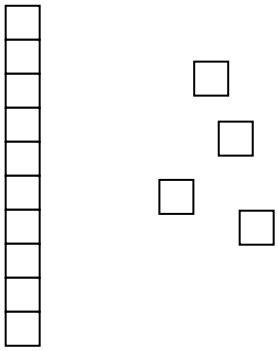	3) 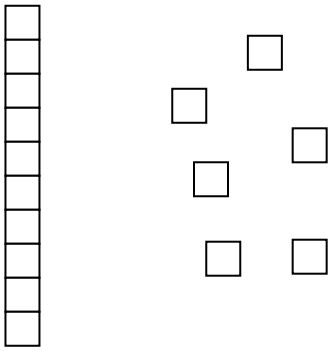
How many?	How many?	How many?

4) 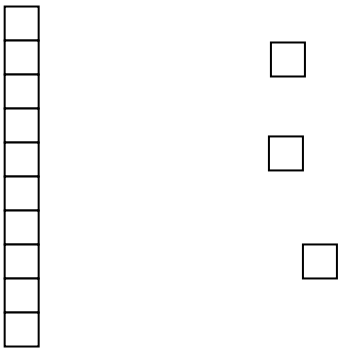	5) 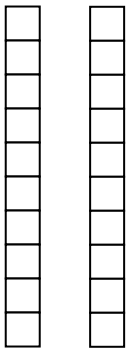	6) 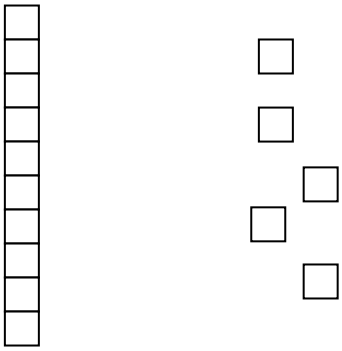
How many?	How many?	How many?

7) 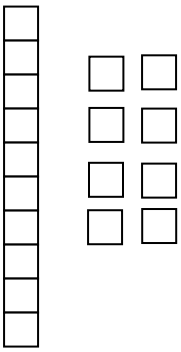	8) 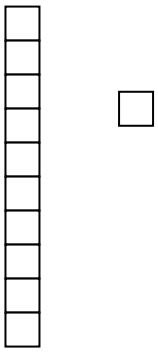	9) 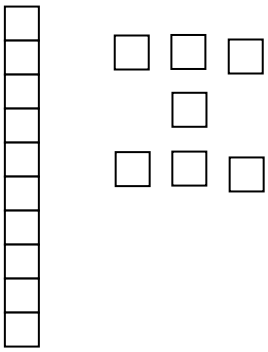
How many?	How many?	How many?

Free Math sheets, Math games and Math help
MATH-SALAMANDERS.COM

Name Date

COUNTING TENS AND ONES TO 20 SHEET 1 ANSWERS

Write down the number of cubes in each box.

Remember to count the TENS first, then the ONES.

1) 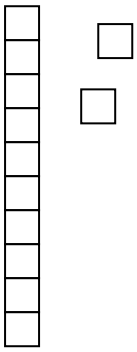	2) 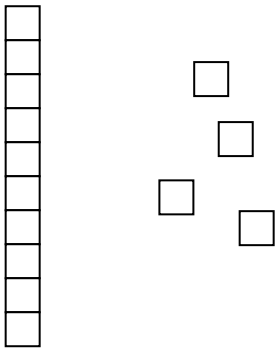	3) 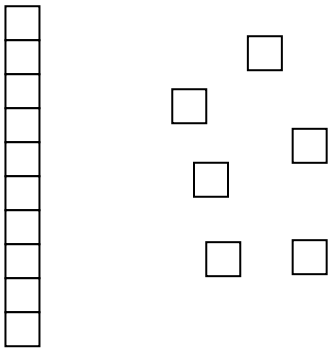
How many? 12	How many? 14	How many? 16
4) 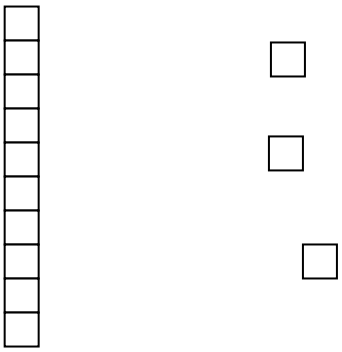	5) 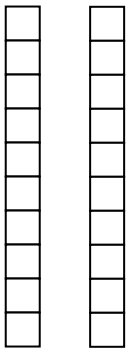	6) 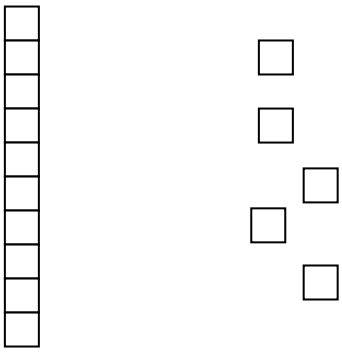
How many? 13	How many? 20	How many? 15
7) 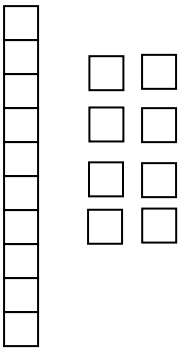	8) 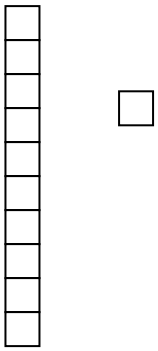	9) 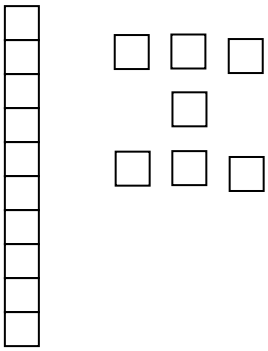
How many? 18	How many? 11	How many? 17

Free Math sheets, Math games and Math help
MATH-SALAMANDERS.COM