Name Date

CHRISTMAS SQUARE ADDING PUZZLE 2C

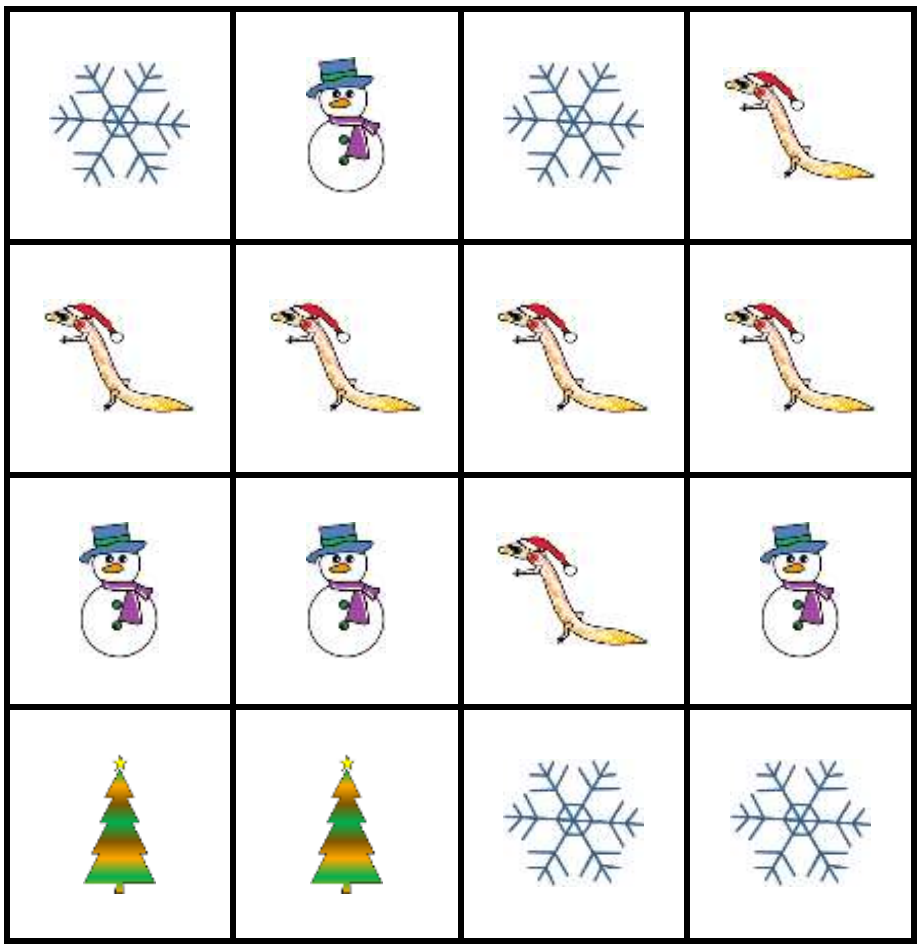

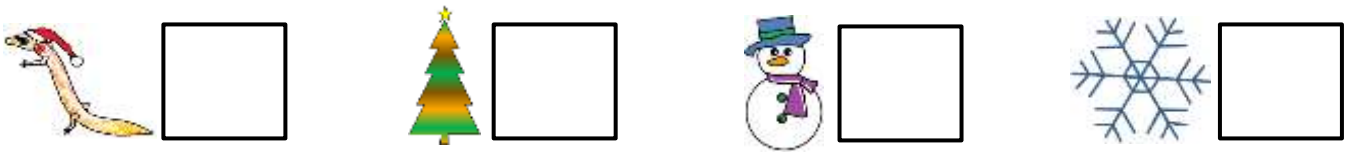

Each picture below is worth a *different* value from 1 to 4.

Use the totals in each row to work out the value of each of the pictures.

= 7

= 8

= 11

= 10

The values of each picture are:

Name Date

CHRISTMAS SQUARE ADDING PUZZLE 2C ANSWERS

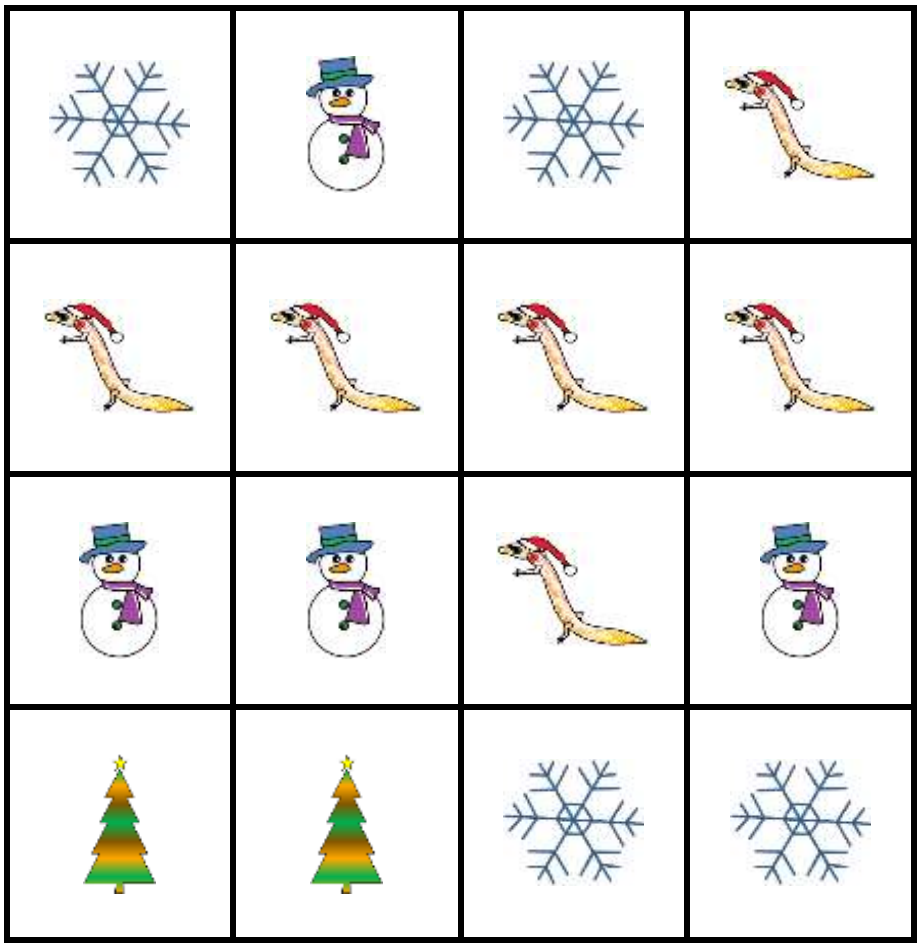

Each picture below is worth a *different* value from 1 to 4.

Use the totals in each row to find out the value of each of the pictures.

= 7

= 8

= 11

= 10

The values of each picture are:

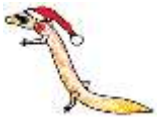 2

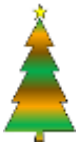 4

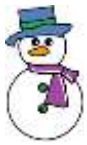 3

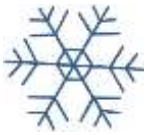 1