Name Date

SNOWFLAKE ADDING MAZE 2A: TARGET 18

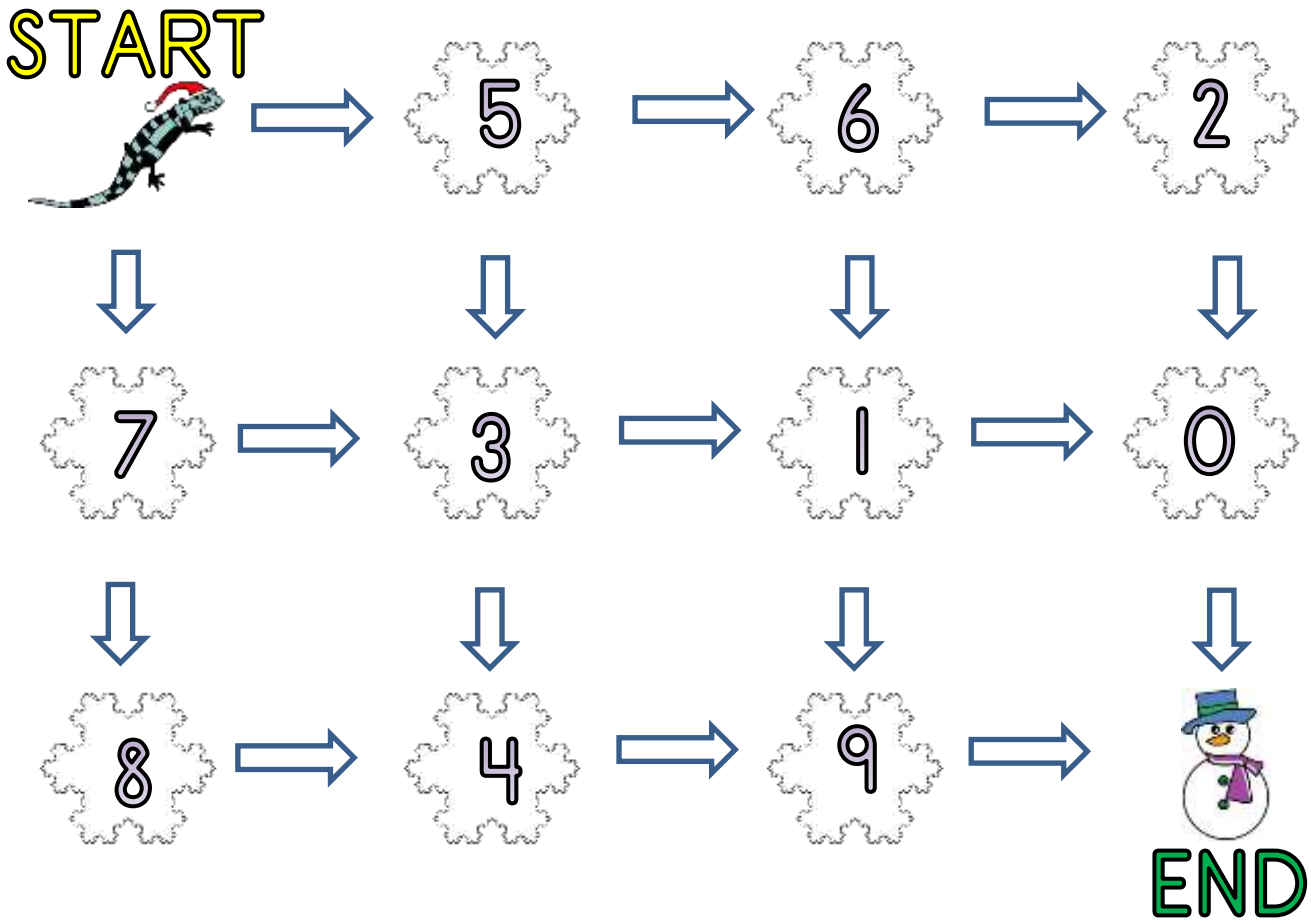

- Start the maze with zero.
- Add on the number on each snowflake as you go.
- You have to get to the finish with a total of 18.
- You must follow one of the arrows each time.

Write down the numbers in the route here:

_____ + _____ + _____ + _____ = 18

<u>Extra Challenge</u>

Find the route with the **highest** total. _____ + _____ + _____ + _____ = _____

Free Math sheets, Math games and Math help
MATH-SALAMANDERS.COM

Name Date

SNOWFLAKE ADDING MAZE 2A: ANSWERS

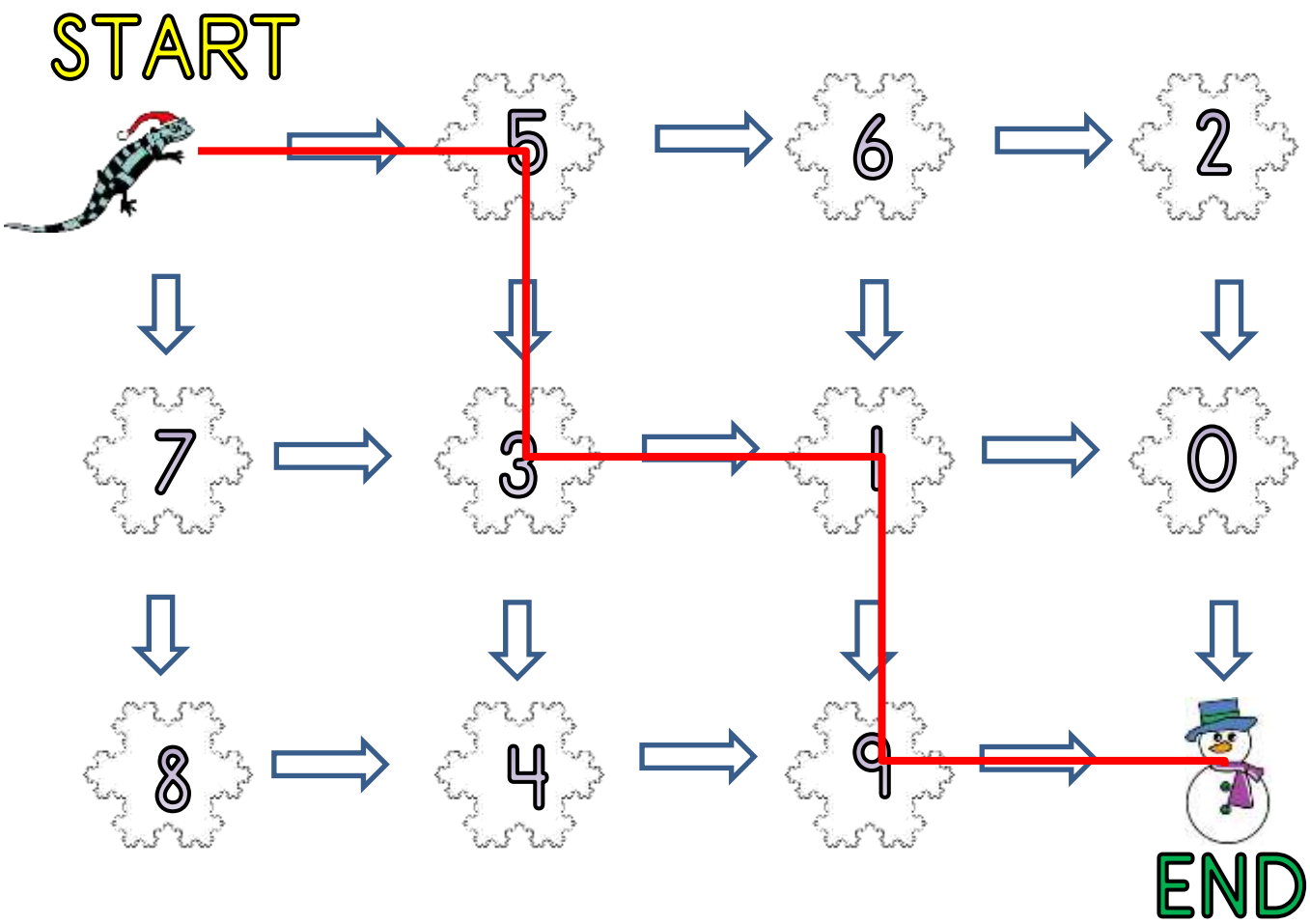

- Start the maze with zero.
- Add on the number on each snowflake as you go.
- You have to get to the finish with a total of 18.
- You must follow one of the arrows each time.

Write down the numbers in the route here:

5 + 3 + 1 + 9 = 18

Extra Challenge

Find the route with the **highest** total. 7 + 8 + 4 + 9 = 28

Free Math sheets, Math games and Math help
MATH-SALAMANDERS.COM