Name Date

CHRISTMAS SQUARE ADDING PUZZLE 3C

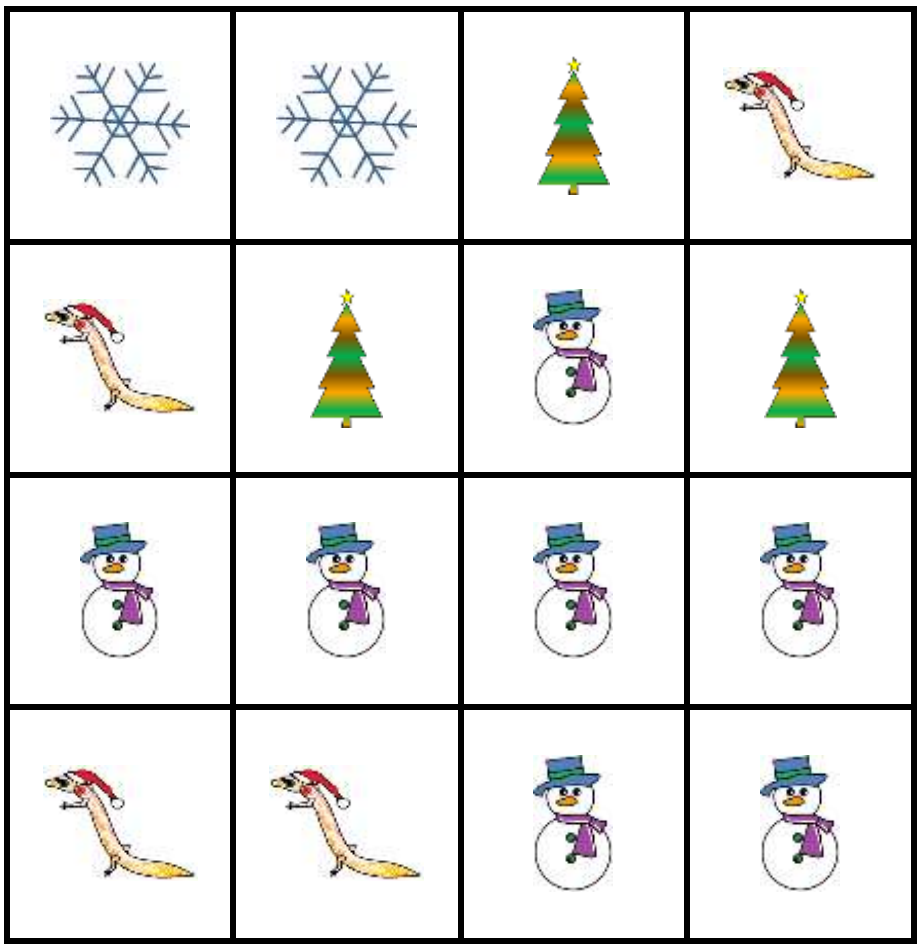

Each picture below is worth a *different* value between 2 and 6 (inclusive).

Use the totals in each row to work out the value of each of the pictures.

= 16

= 19

= 24

= 18

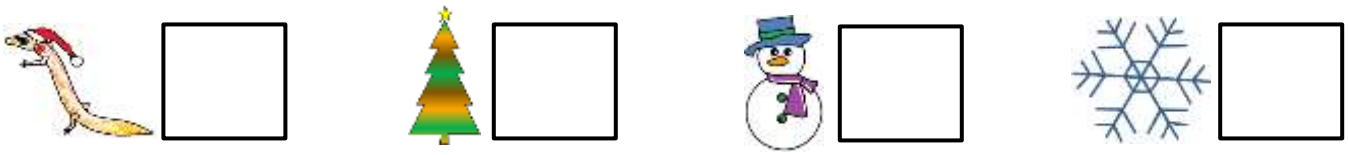

The values of each picture are:

Name Date

CHRISTMAS SQUARE ADDING PUZZLE 3C

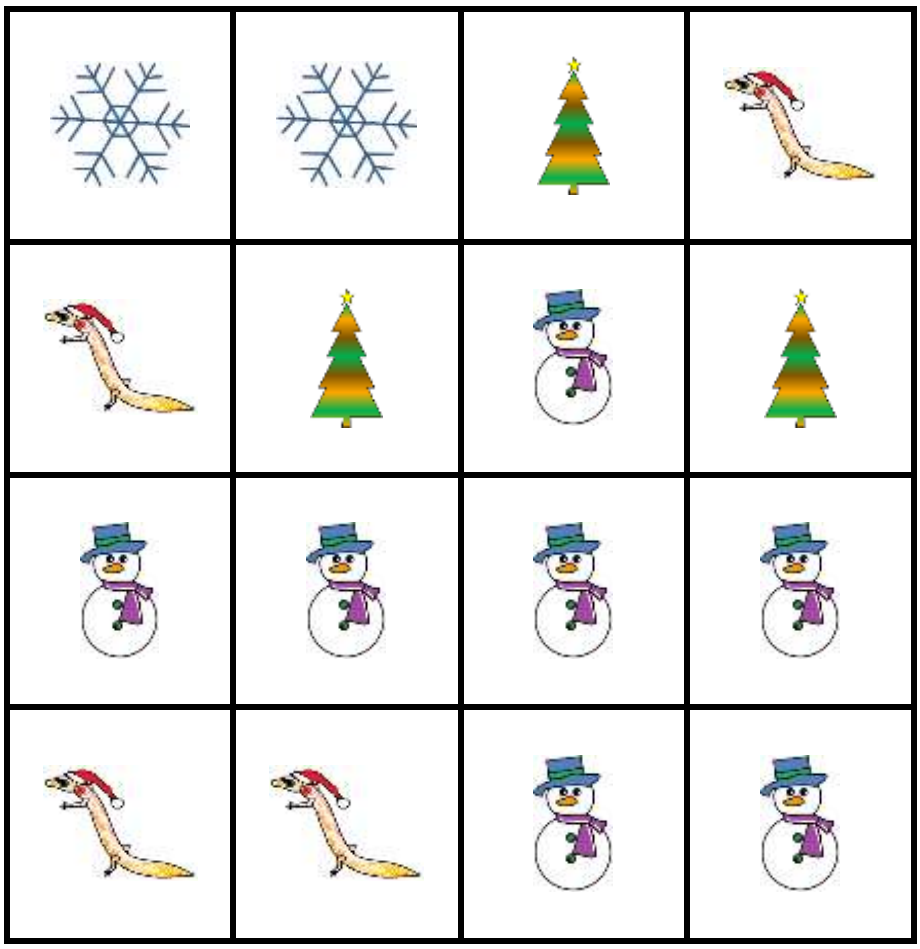

Each picture below is worth a *different* value between 2 and 6 (inclusive).

Use the totals in each row to work out the value of each of the pictures.

= 16

= 19

= 24

= 18

The values of each picture are:

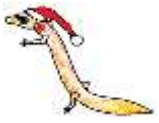 3

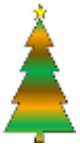 5

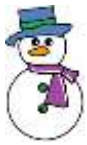 6

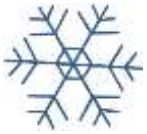 4

Free Math sheets, Math games and Math help
MATH-SALAMANDERS.COM