Name Date

CHRISTMAS SQUARE ADDING PUZZLE 3D

Each picture below is worth a *different* value between 1 and 6 (inclusive).

Use the totals in each row to work out the value of each of the pictures.

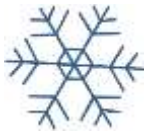	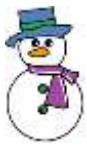	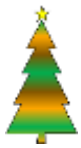	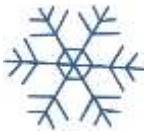	= 17
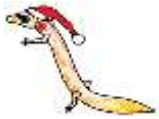	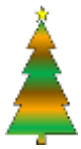	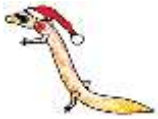	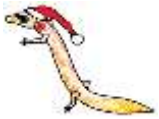	= 11
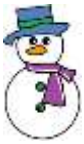	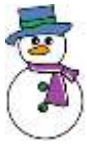	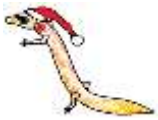	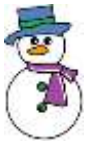	= 20
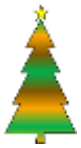	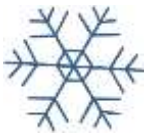	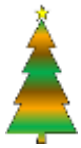	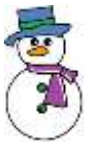	= 19

The values of each picture are:

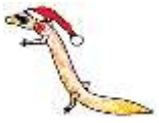 ☐ 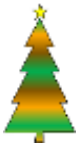 ☐ 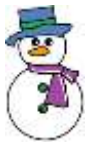 ☐ 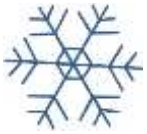 ☐

Free Math sheets, Math games and Math help
MATH-SALAMANDERS.COM

Name Date

CHRISTMAS SQUARE ADDING PUZZLE 3D ANSWERS

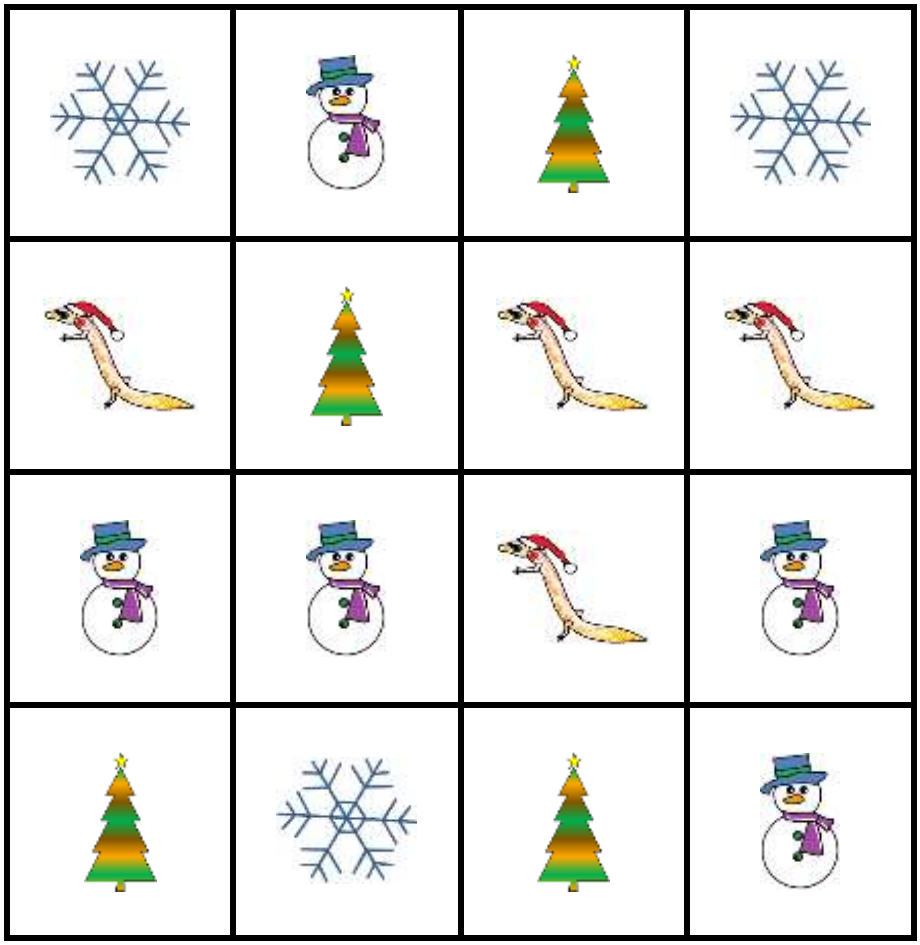

Each picture below is worth a *different* value between 1 and 6 (inclusive).

Use the totals in each row to work out the value of each of the pictures.

= 17

= 11

= 20

= 19

The values of each picture are:

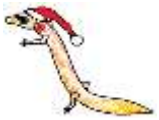 2

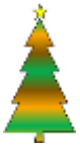 5

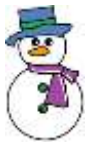 6

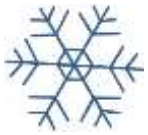 3

Free Math sheets, Math games and Math help
MATH-SALAMANDERS.COM