Name Date

CHRISTMAS SQUARE ADDING PUZZLE 4A

Each picture below has a value shown in the box beside it.

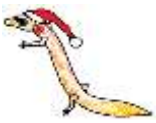 0.4 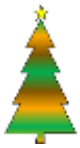 0.5 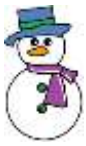 0.2 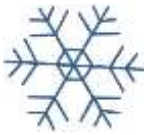 0.6

Work out the total of each horizontal and vertical line of the puzzle.

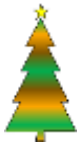	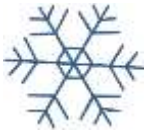	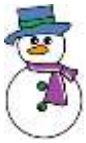	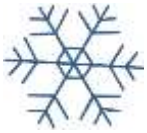	= 1.9
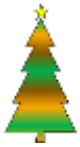	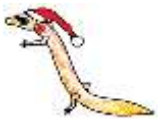	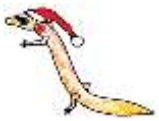	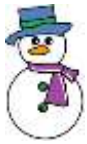	= _____
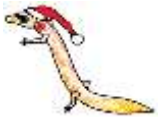	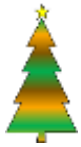	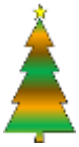	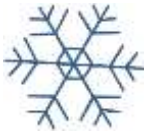	= _____
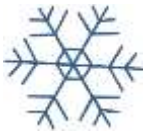	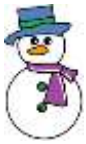	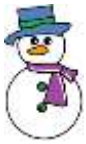	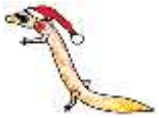	= _____

= _____ = _____ = _____ = _____

Name Date

CHRISTMAS SQUARE ADDING PUZZLE 4A ANSWERS

Each picture below has a value shown in the box beside it.

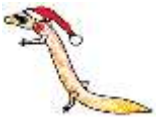 0.4 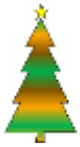 0.5 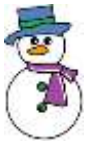 0.2 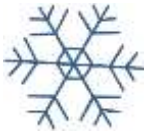 0.6

Work out the total of each horizontal and vertical line of the puzzle.

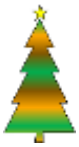	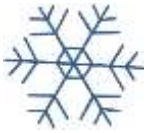	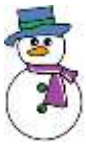	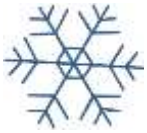	= 1.9
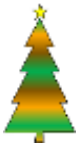	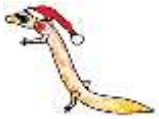	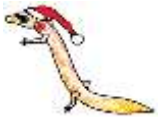	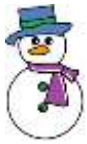	= 1.5
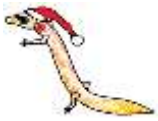	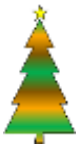	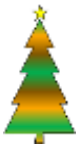	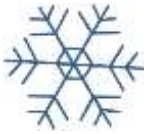	= 2
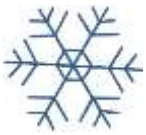	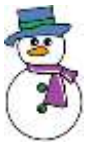	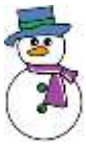	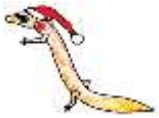	= 1.4
= 2	= 1.7	= 1.3	= 1.8	

Free Math sheets, Math games and Math help
MATH-SALAMANDERS.COM