Name Date

CHRISTMAS SQUARE ADDING PUZZLE 4D

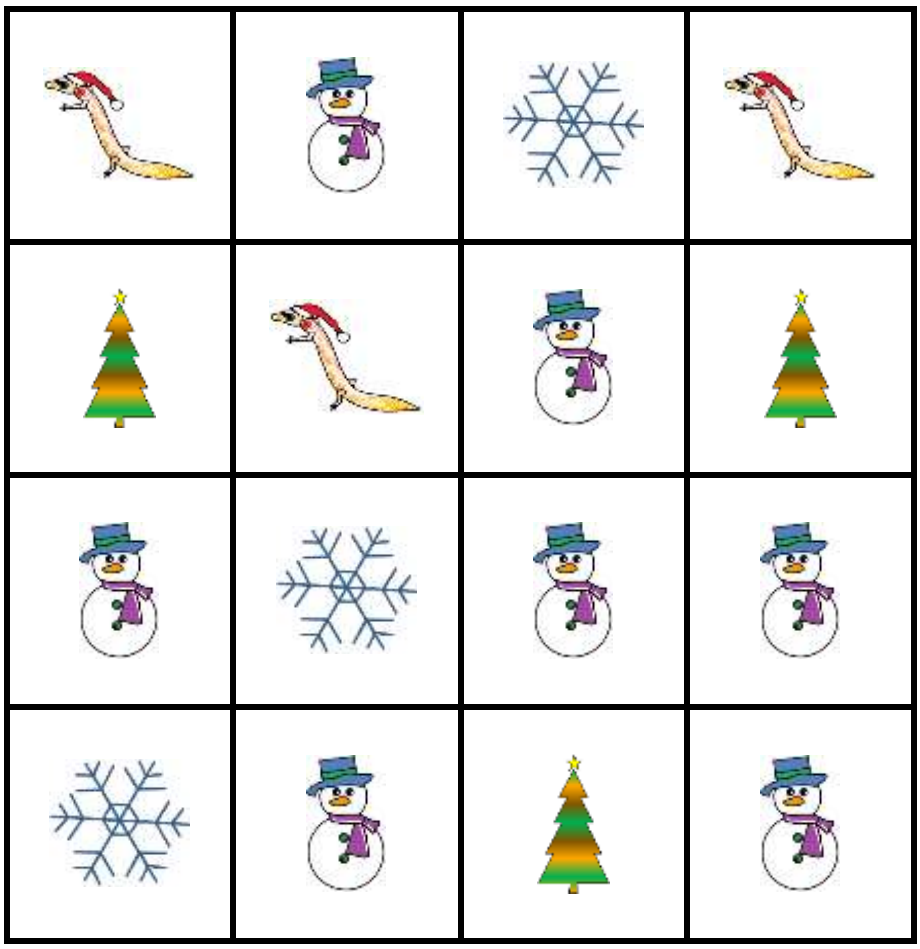

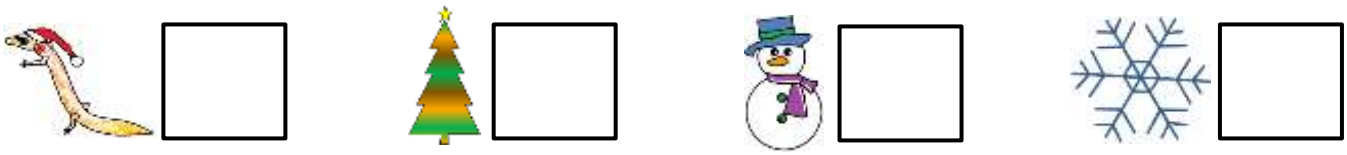

Each picture below is worth a *different* single-digit value.

Use the totals in each row to work out the value of each of the pictures.

= 21

= 25

= 19

= 23

The values of each picture are:

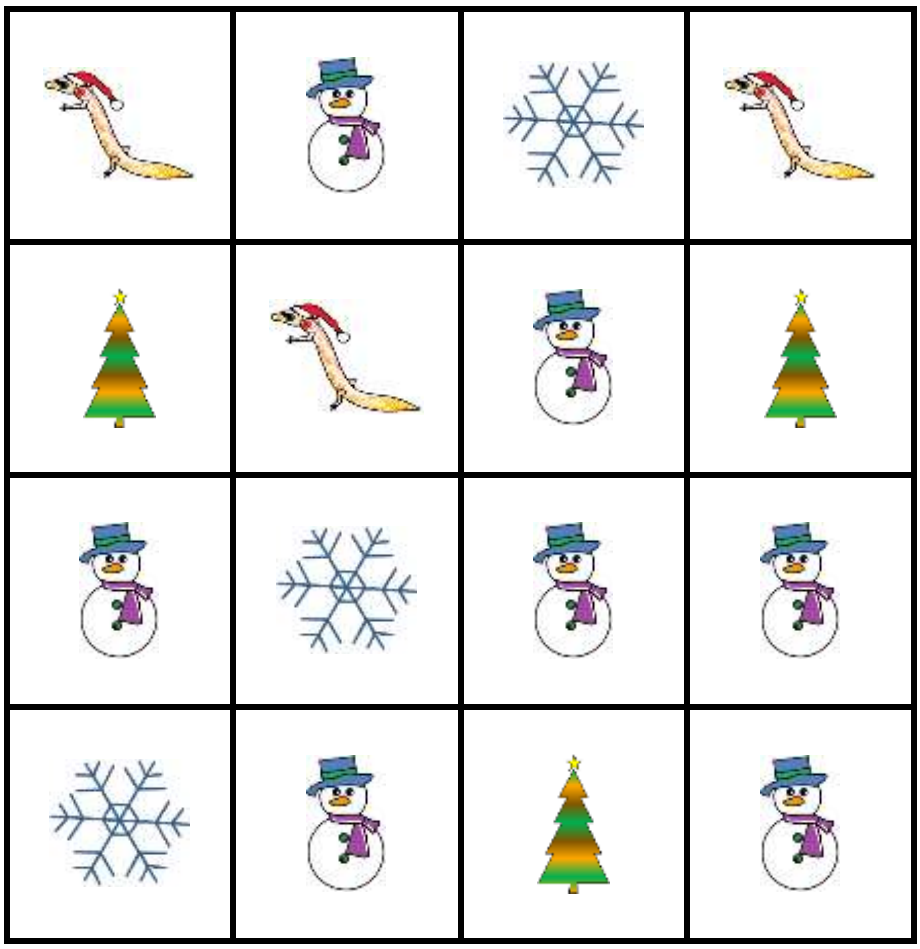

Name Date

CHRISTMAS SQUARE ADDING PUZZLE 4D

Each picture below is worth a *different* single-digit value.

Use the totals in each row to work out the value of each of the pictures.

= 21

= 25

= 19

= 23

The values of each picture are:

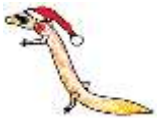 5

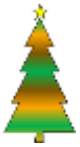 8

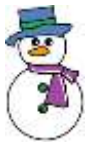 4

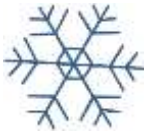 7