Name Date

CHRISTMAS SQUARE ADDING PUZZLE 5C

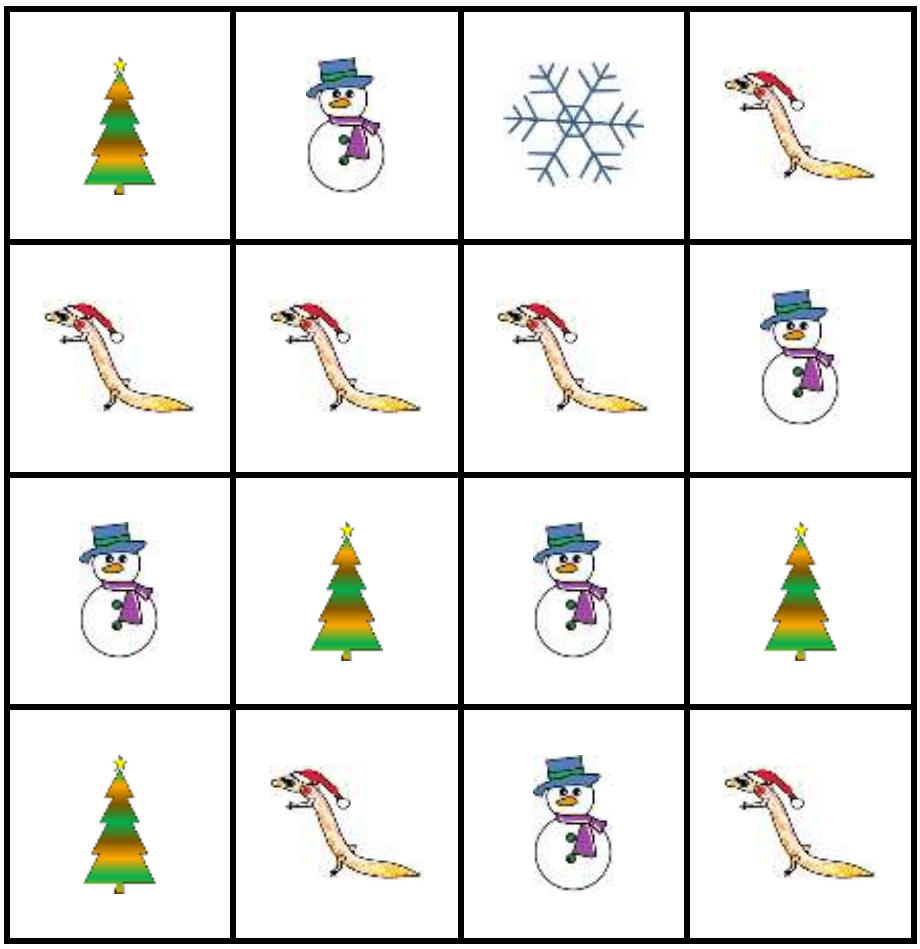

Each picture below is worth a *different* single-digit value.

Use the totals in each row to work out the value of each of the pictures.

= 24

= 32

= 18

= 27

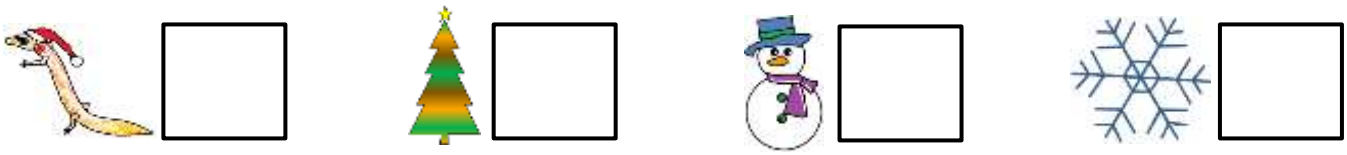

The values of each picture are:

Name Date

CHRISTMAS SQUARE ADDING PUZZLE 5C ANSWERS

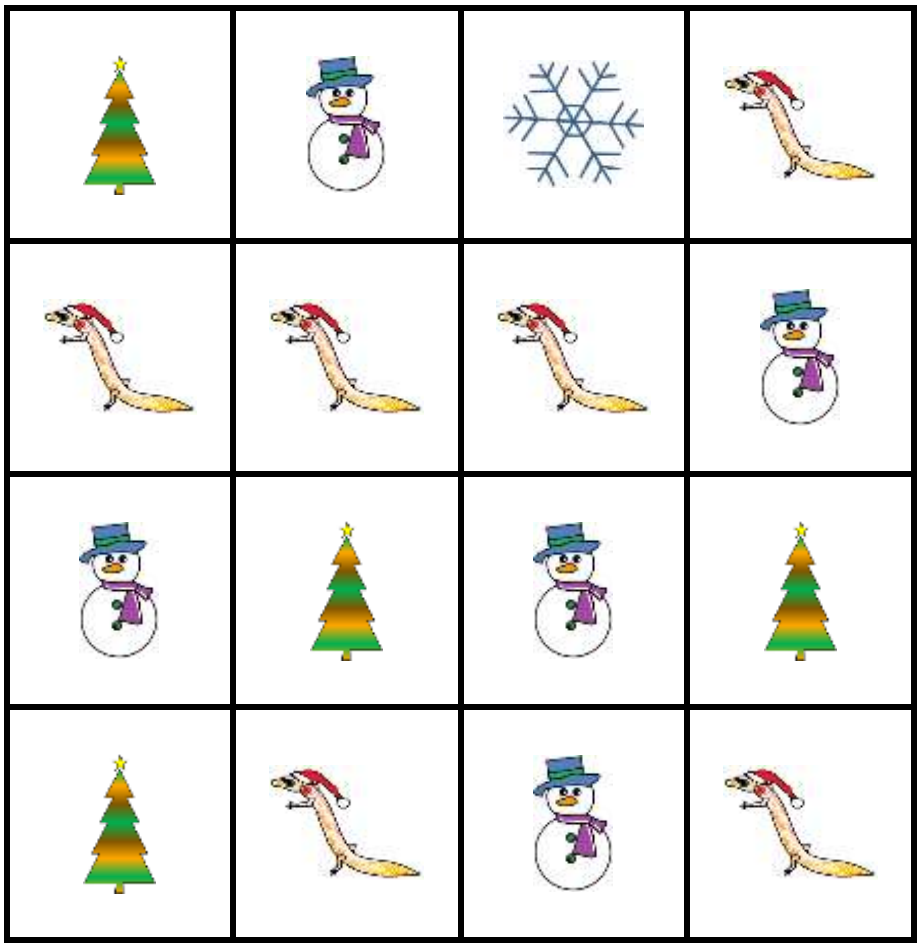

Each picture below is worth a *different* single-digit value.

Use the totals in each row to work out the value of each of the pictures.

= 24

= 32

= 18

= 27

The values of each picture are:

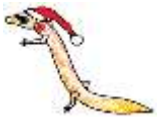 9

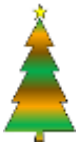 4

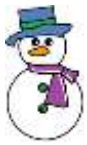 5

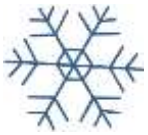 6

Free Math sheets, Math games and Math help
MATH-SALAMANDERS.COM