Name Date

HALLOWEEN PICTURE PUZZLE 3

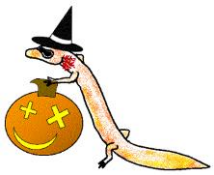

Each Halloween object is worth a *different* integer between 1 and 6 (inclusive).

Use the row totals to work out the value of each object.

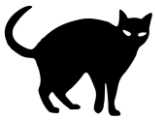	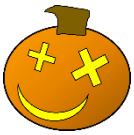	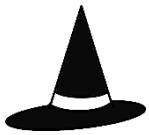	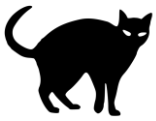	= 13
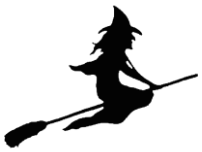	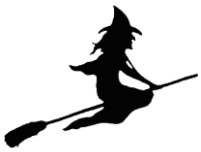	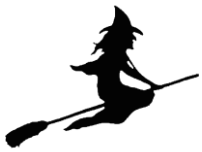	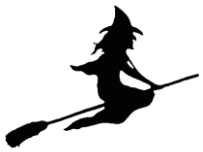	= 24
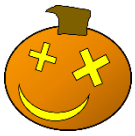	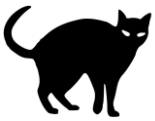	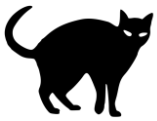	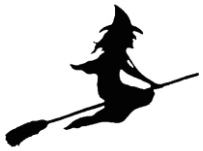	= 14
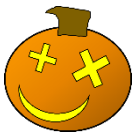	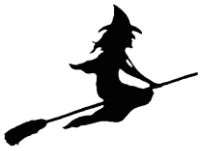	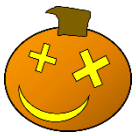	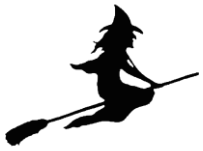	= 20

Record the value of each Halloween object below.

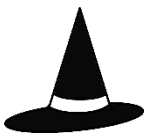 ☐ 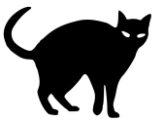 ☐ 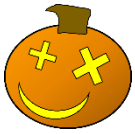 ☐ 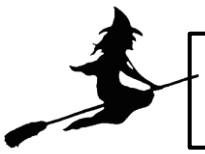 ☐

Name Date

HALLOWEEN PICTURE PUZZLE 3 ANSWERS

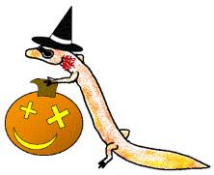

Each Halloween object is worth a *different* integer between 1 and 6 (inclusive).

Use the row totals to work out the value of each object.

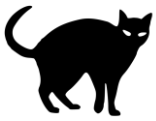	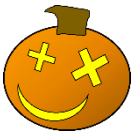	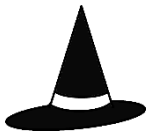	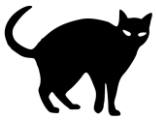	= 13
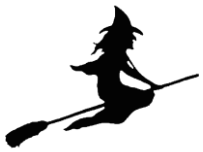	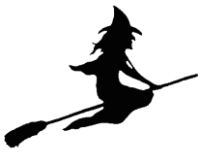	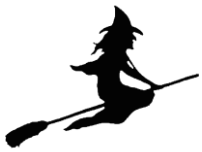	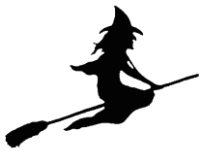	= 24
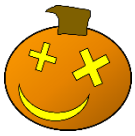	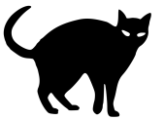	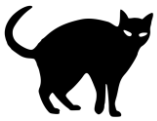	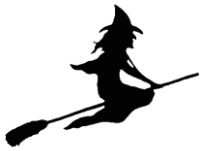	= 14
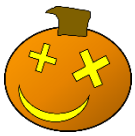	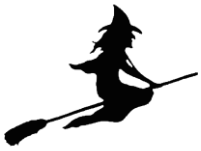	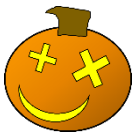	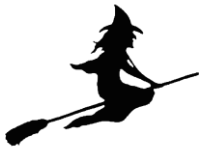	= 20

Record the value of each Halloween object below..

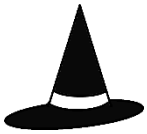 5

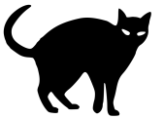 2

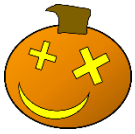 4

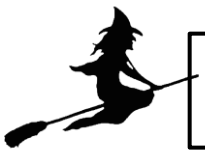 6