Name Date

HALLOWEEN PICTURE PUZZLE 4

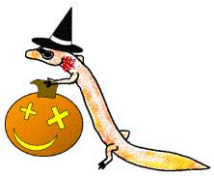

Each Halloween object is worth a *different* integer value between 1 and 6 (inclusive).

Use the row totals to work out the value of each object.

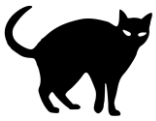	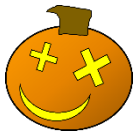	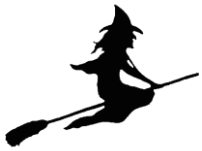	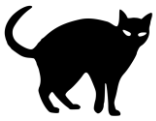	= 12
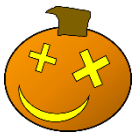	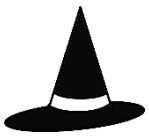	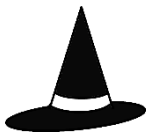	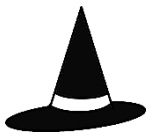	= 20
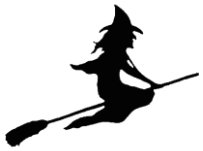	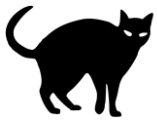	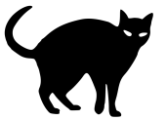	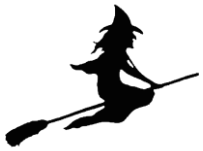	= 14
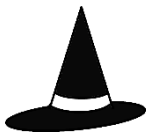	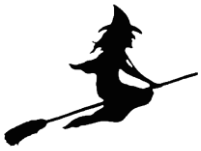	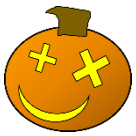	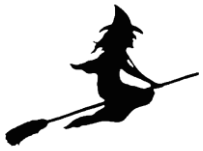	= 16

Record the value of each Halloween object below..

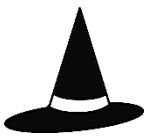 ☐ 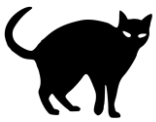 ☐ 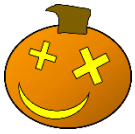 ☐ 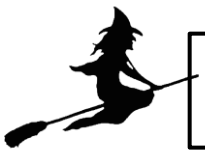 ☐

Free Math sheets, Math games and Math help
MATH-SALAMANDERS.COM

Name Date

HALLOWEEN PICTURE PUZZLE 4 ANSWERS

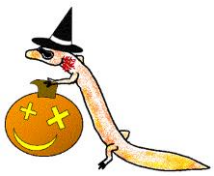

Each Halloween object is worth a *different* integer value between 1 and 6 (inclusive).

Use the row totals to work out the value of each object.

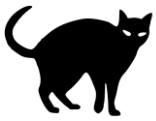	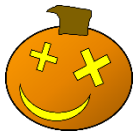	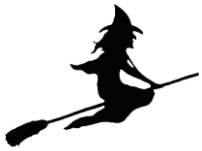	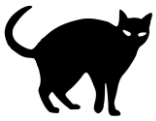	= 12
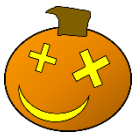	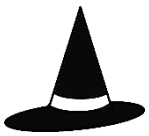	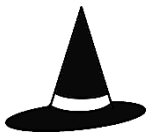	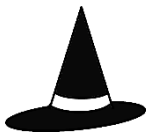	= 20
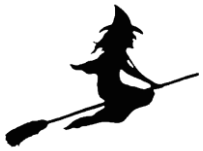	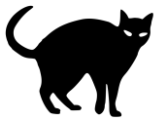	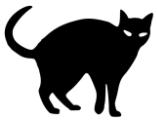	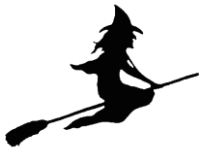	= 14
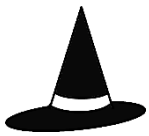	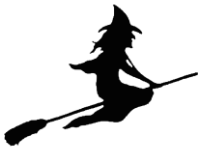	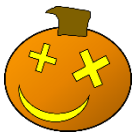	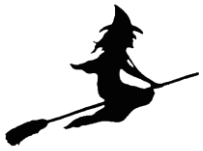	= 16

Record the value of each Halloween object below..

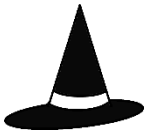 6

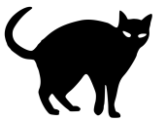 3

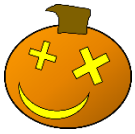 2

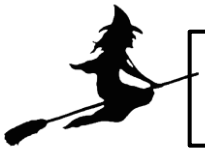 4