Name Date

HALLOWEEN PICTURE PUZZLE 5

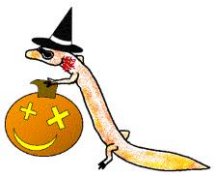

Each Halloween object is worth a *different* integer value up to (and including) 7.

Use the row totals to work out the value of each object.

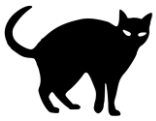	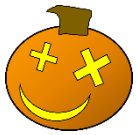	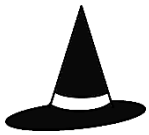	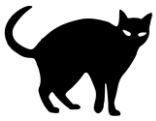	= 23
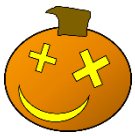	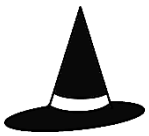	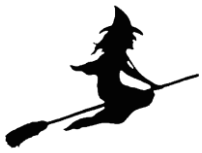	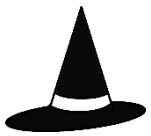	= 20
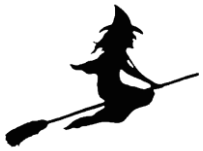	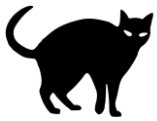	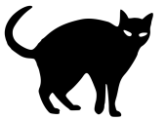	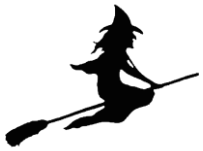	= 26
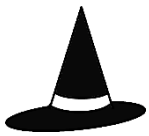	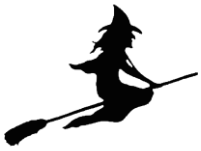	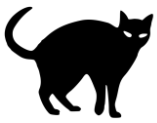	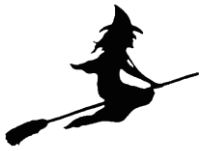	= 24

Record the value of each Halloween object below..

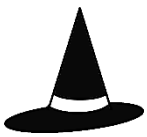 ☐ 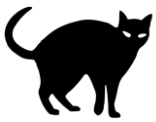 ☐ 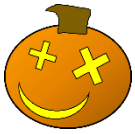 ☐ 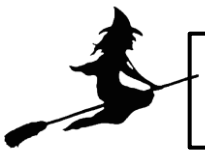 ☐

Free Math sheets, Math games and Math help
MATH-SALAMANDERS.COM

Name Date

HALLOWEEN PICTURE PUZZLE 5 ANSWERS

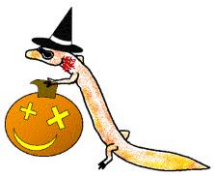

Each Halloween object is worth a *different* integer value up to (and including) 7.

Use the row totals to work out the value of each object.

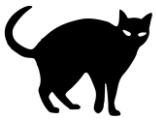	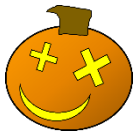	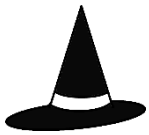	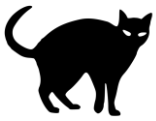	= 23
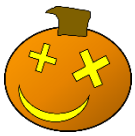	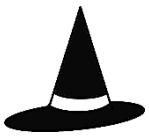	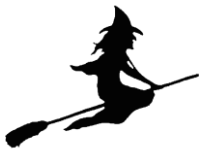	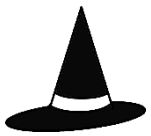	= 20
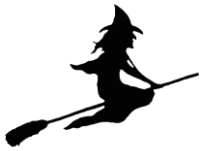	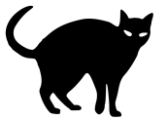	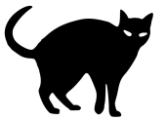	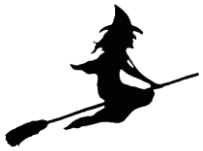	= 26
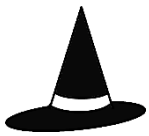	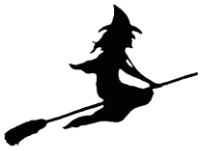	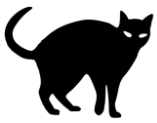	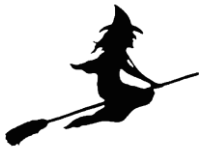	= 24

Record the value of each Halloween object below..

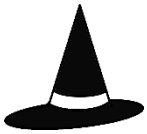 5

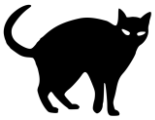 7

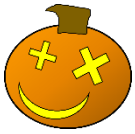 4

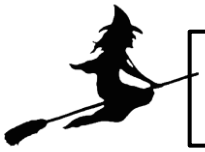 6

Free Math sheets, Math games and Math help
MATH-SALAMANDERS.COM