Name Date

ANIMAL SUBTRACTION TO 10 SHEET 2A

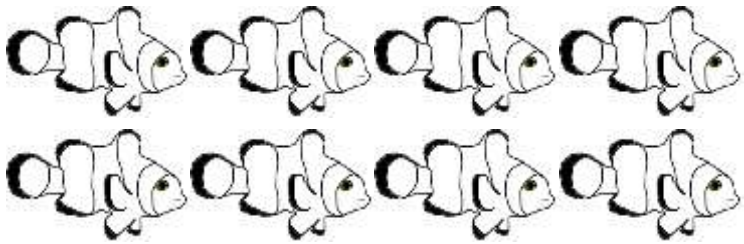

Cross out the animals to help you work out these subtractions.

8 – 2 = ☐

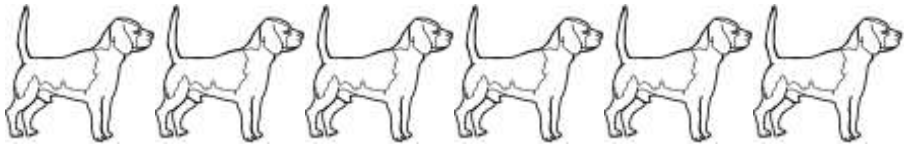

6 – 5 = ☐

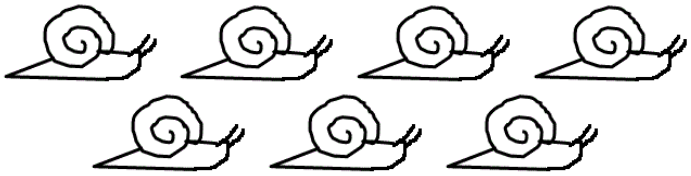

7 – 4 = ☐

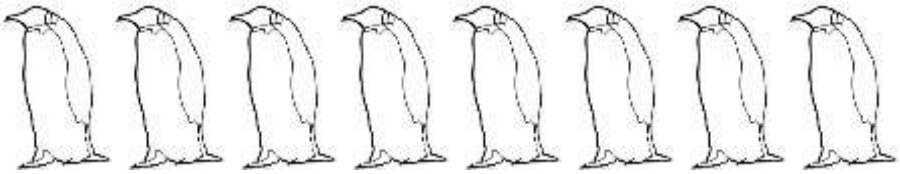

8 – 2 = ☐

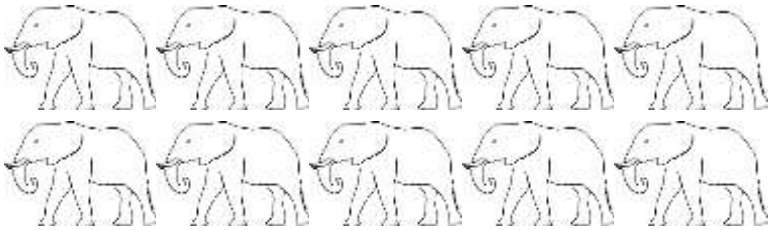

10 – 2 = ☐

Name Date

ANIMAL SUBTRACTION TO 10 SHEET 2A ANSWERS

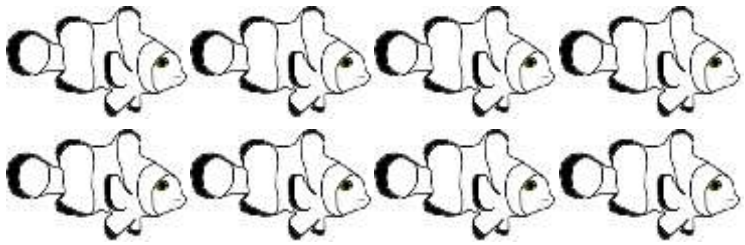

8 – 2 = 6

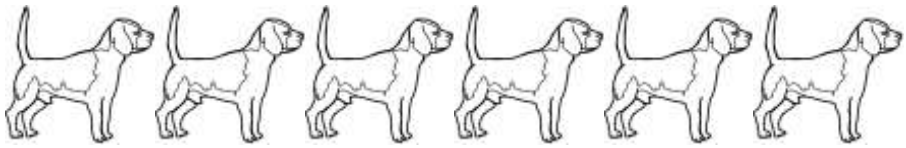

6 – 5 = 1

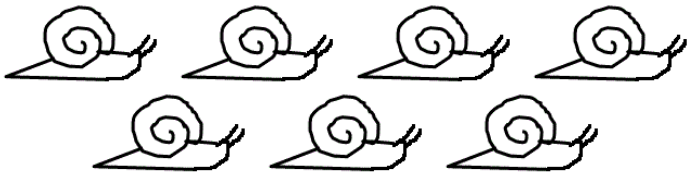

7 – 4 = 3

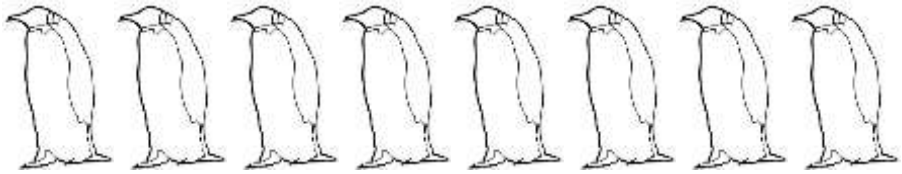

8 – 2 = 6

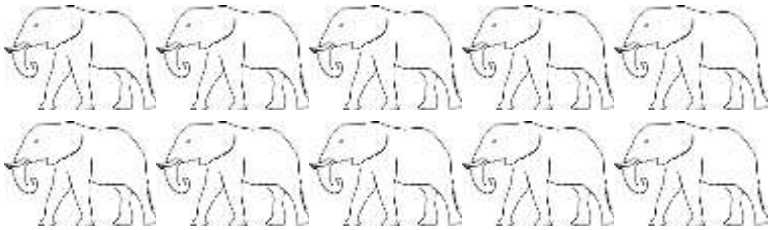

10 – 2 = 8

Free Math sheets, Math games and Math help
MATH-SALAMANDERS.COM