Name Date

ANIMAL SUBTRACTION TO 10 SHEET 4A

Cross out the animals to help you work out these subtractions.

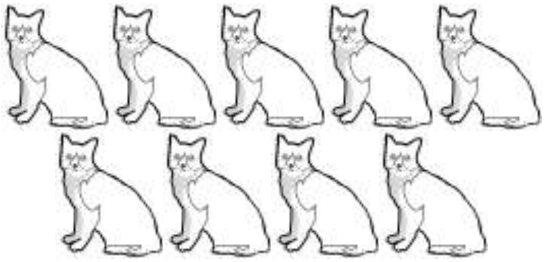

9 – 6 = ☐

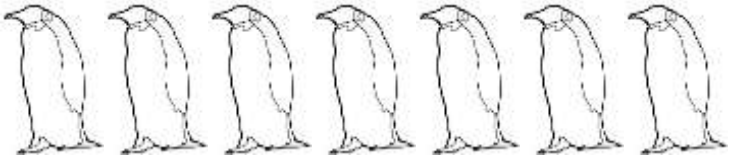

7 – 5 = ☐

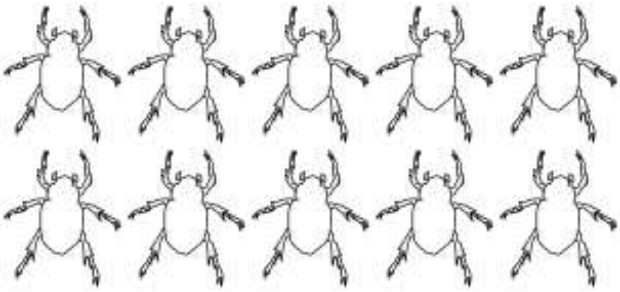

10 – 7 = ☐

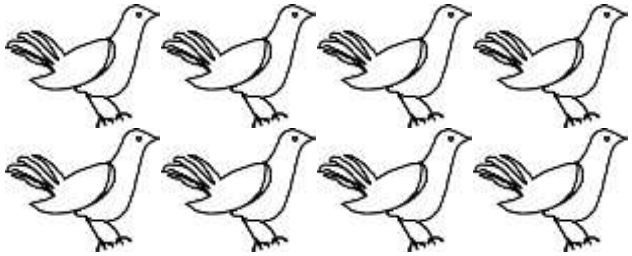

8 – 7 = ☐

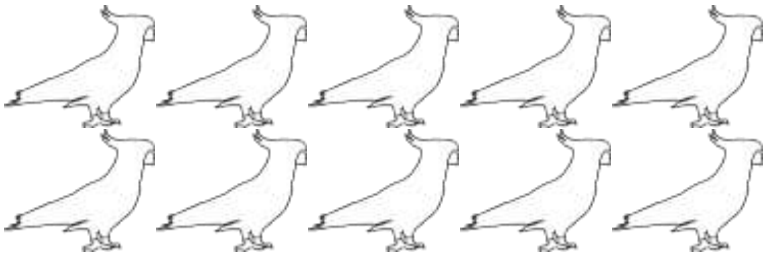

10 – 4 = ☐

Name Date

ANIMAL SUBTRACTION TO 10 SHEET 4A ANSWERS

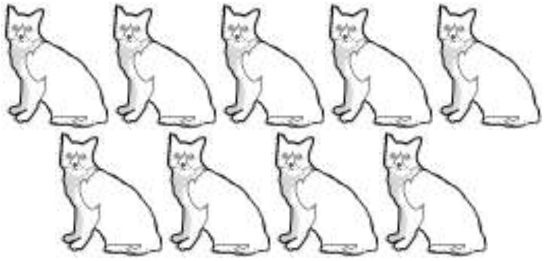

9 – 6 = 3

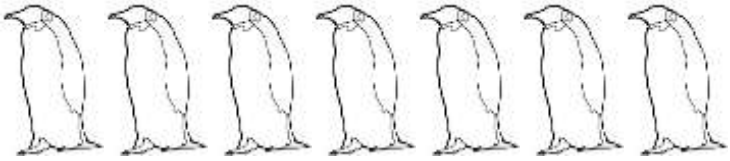

7 – 5 = 2

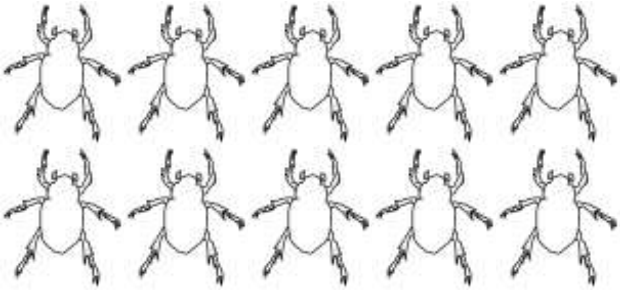

10 – 7 = 3

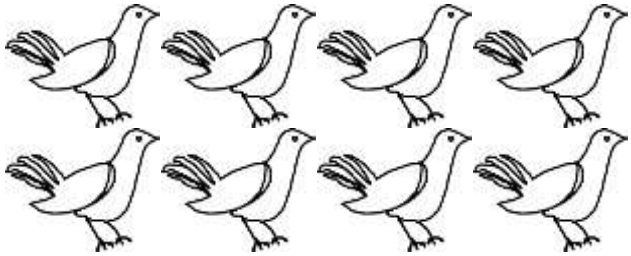

8 – 7 = 1

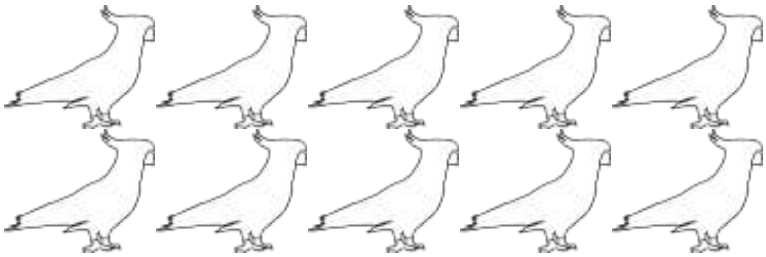

10 – 4 = 6

Free Math sheets, Math games and Math help
MATH-SALAMANDERS.COM