Name Date

SUBTRACTION SENTENCES TO 10 SHEET 4

Draw lines to match the picture to the subtraction problem and answer.

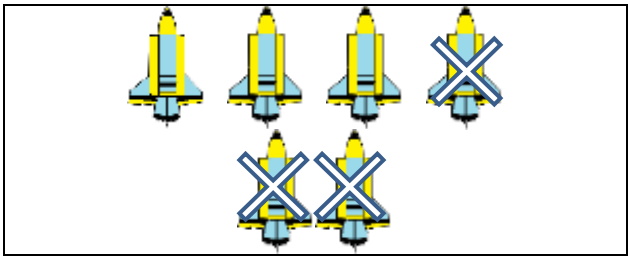

6 – 3 = 3

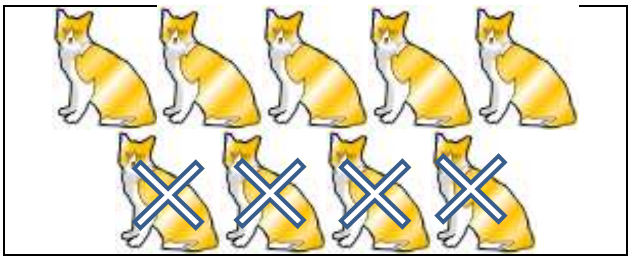

7 – 3 = 4

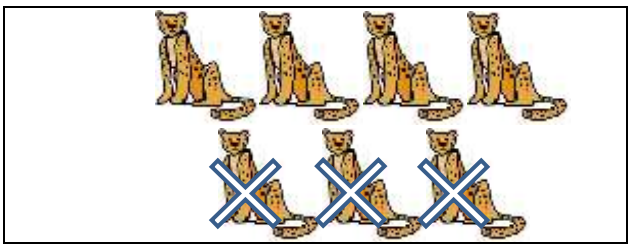

9 – 4 = 5

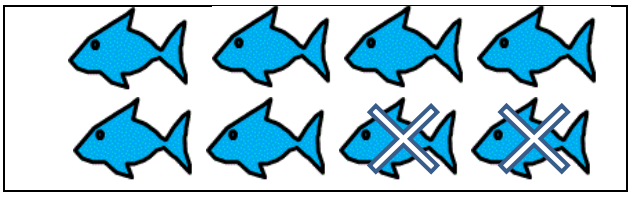

10 – 3 = 7

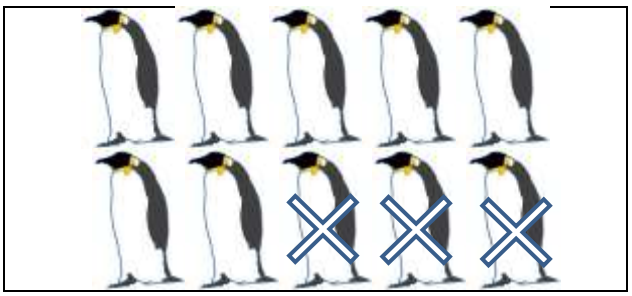

8 – 2 = 6

Free Math sheets, Math games and Math help
MATH-SALAMANDERS.COM

Name Date

SUBTRACTION SENTENCES TO 10 SHEET 4 ANSWERS

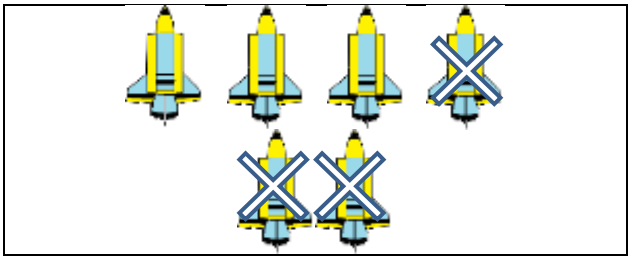

6 – 3 = 3

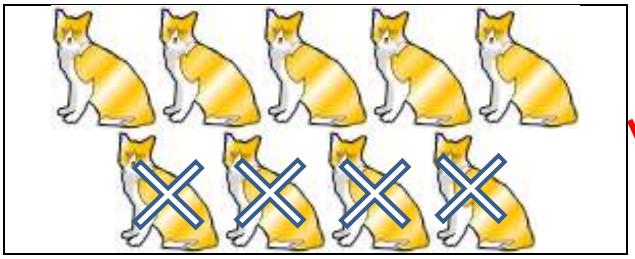

7 – 3 = 4

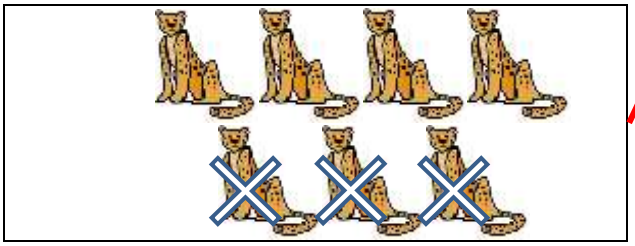

9 – 4 = 5

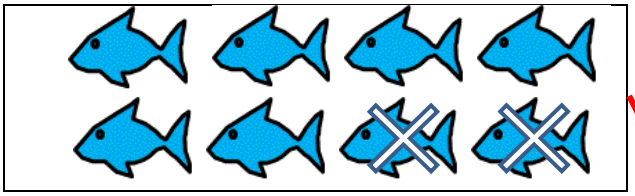

10 – 3 = 7

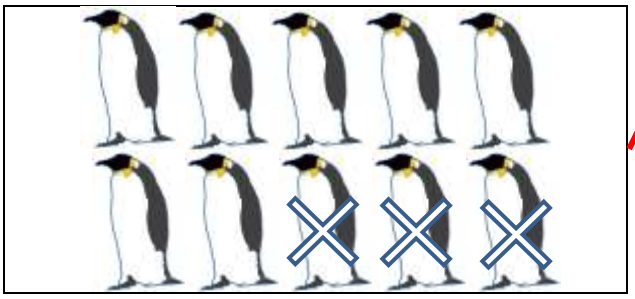

8 – 2 = 6

Free Math sheets, Math games and Math help
MATH-SALAMANDERS.COM