Name Date

2 TIMES TABLE - CARS SHEET 1

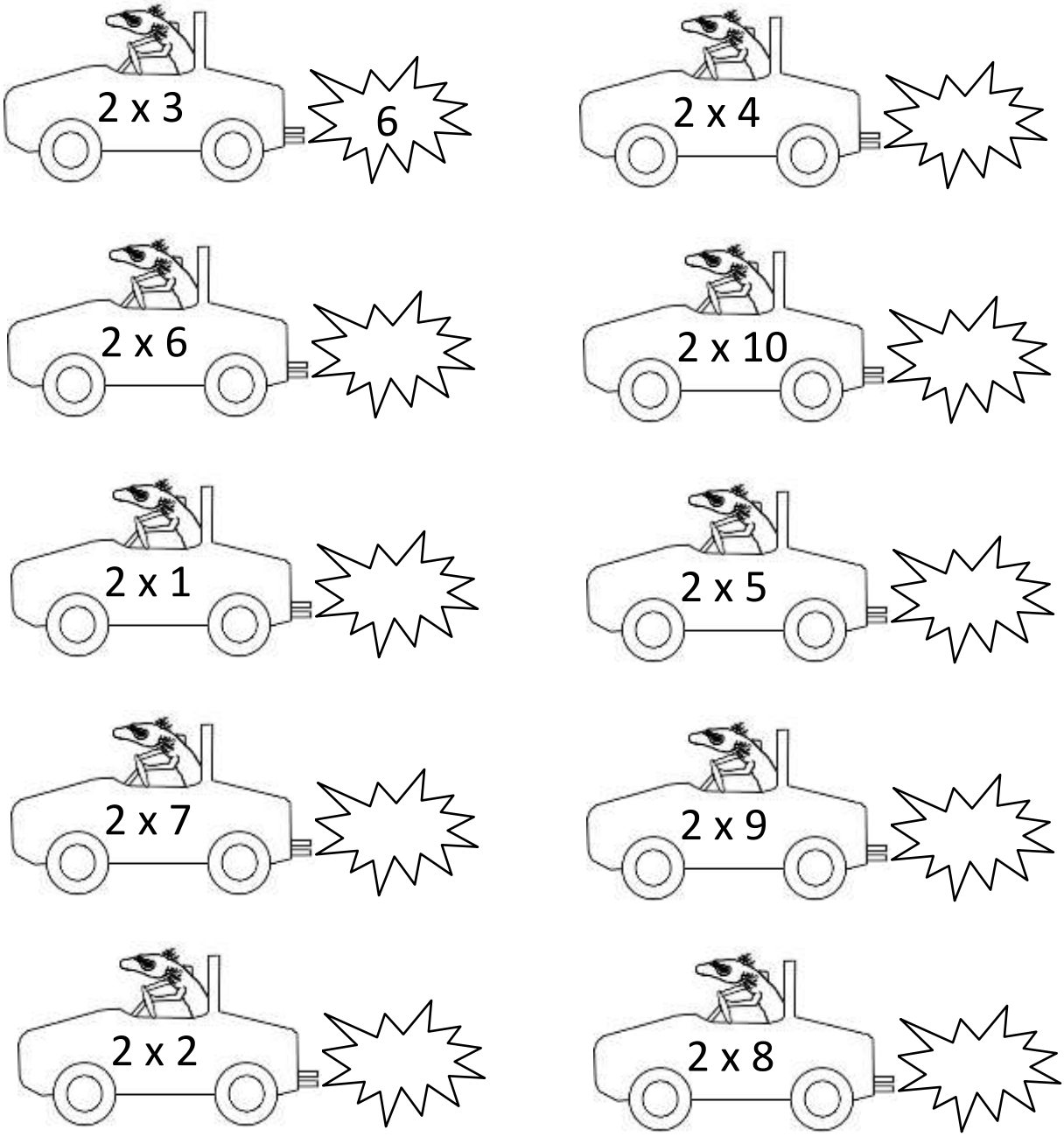

Write the answers to these multiplication facts in the smoke clouds.

Can you find pairs of smoke clouds with a total of 18?

Name Date

2 TIMES TABLE - CARS SHEET 1 ANSWERS

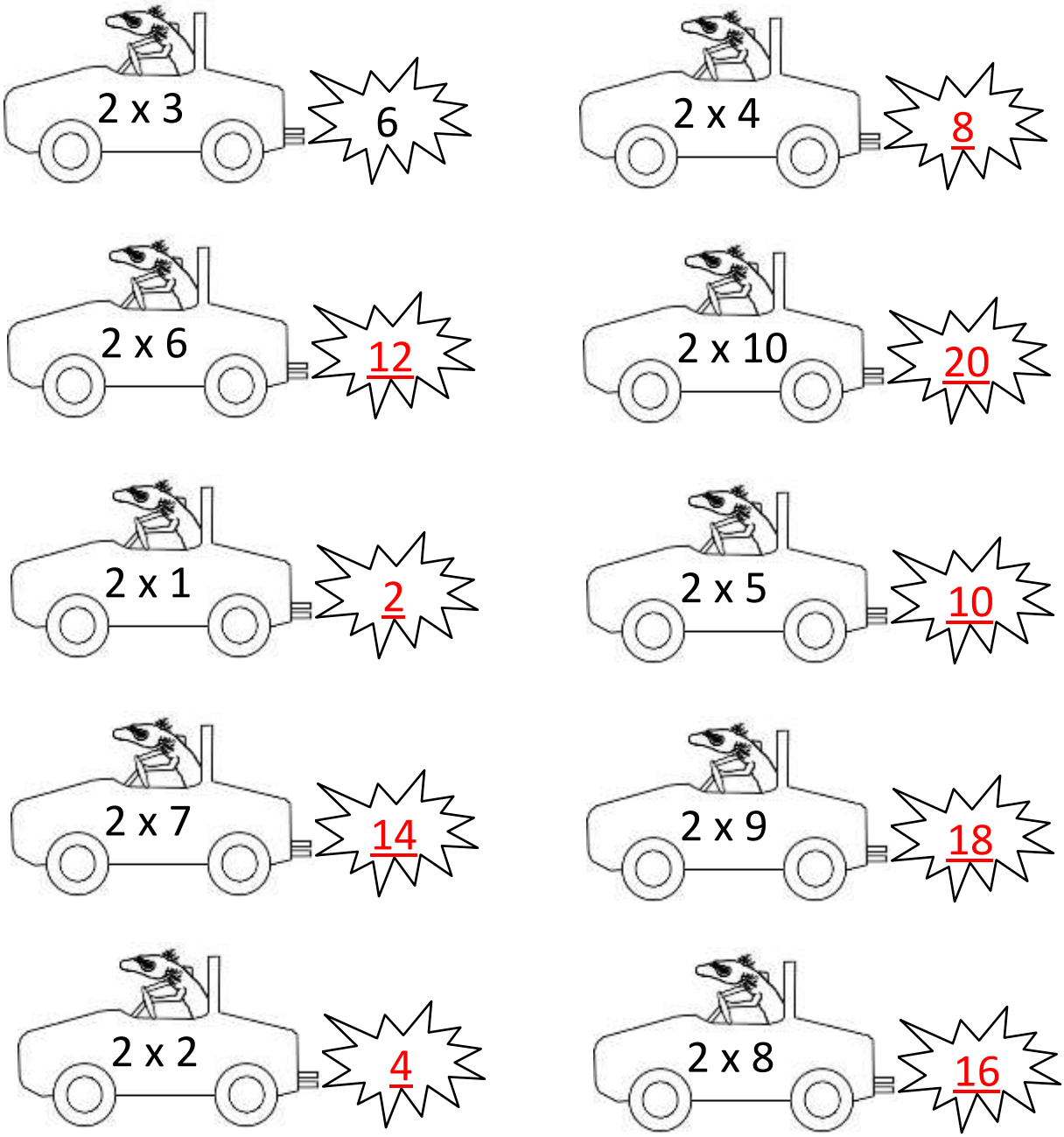

Write the answers to these multiplication facts in the smoke clouds.

Can you find pairs of smoke clouds with a total of 18?

2 + 16; 4 + 14; 6 + 12; 8 + 10

Free Math sheets, Math games and Math help
MATH-SALAMANDERS.COM