Name Date

2 TIMES TABLE - CARS SHEET 2 (x and ÷)

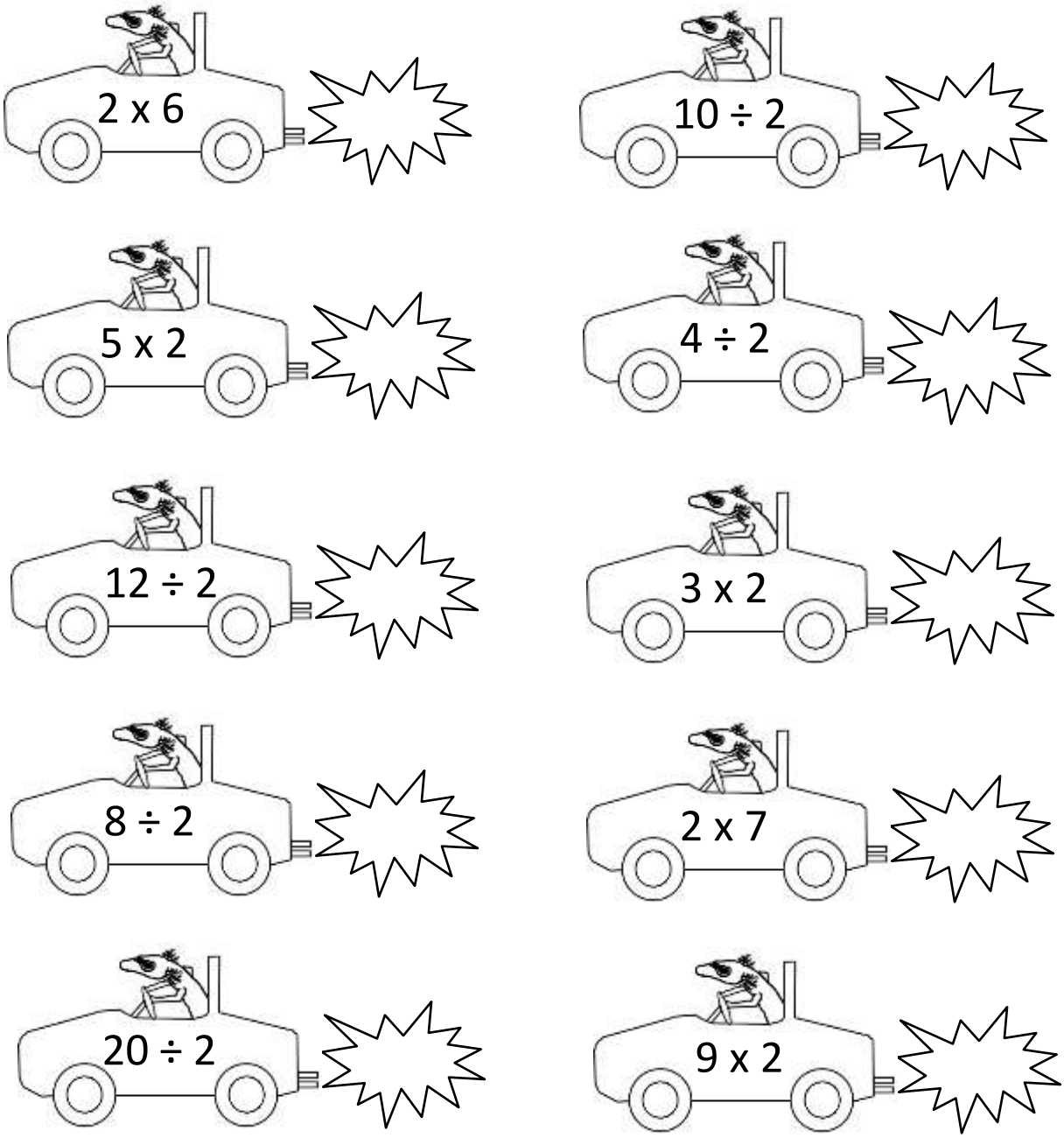

Write the answers to these multiplication and division facts in the smoke clouds. Can you find 3 smoke clouds with a total of 32? Shade them in.

Name Date

2 TIMES TABLE - CARS SHEET 2 ANSWERS

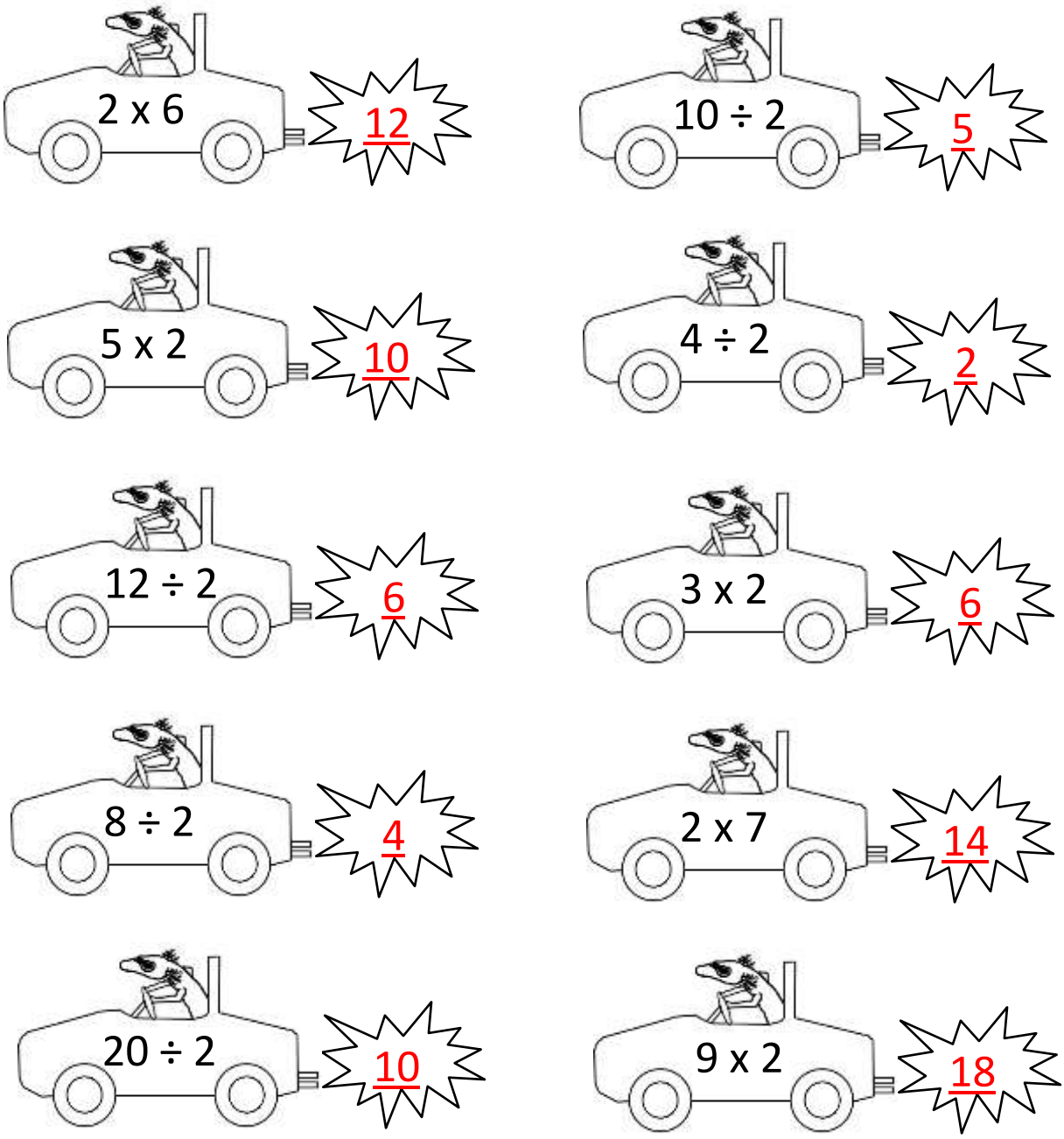

Write the answers to these multiplication and division facts in the smoke clouds. Can you find 3 smoke clouds with a total of 32? Shade them in.

4 + 10 + 18; 10 + 10 + 12; 6 + 12 + 14; etc