Name Date

2 TIMES TABLE - SALAMANDER SHEET 1

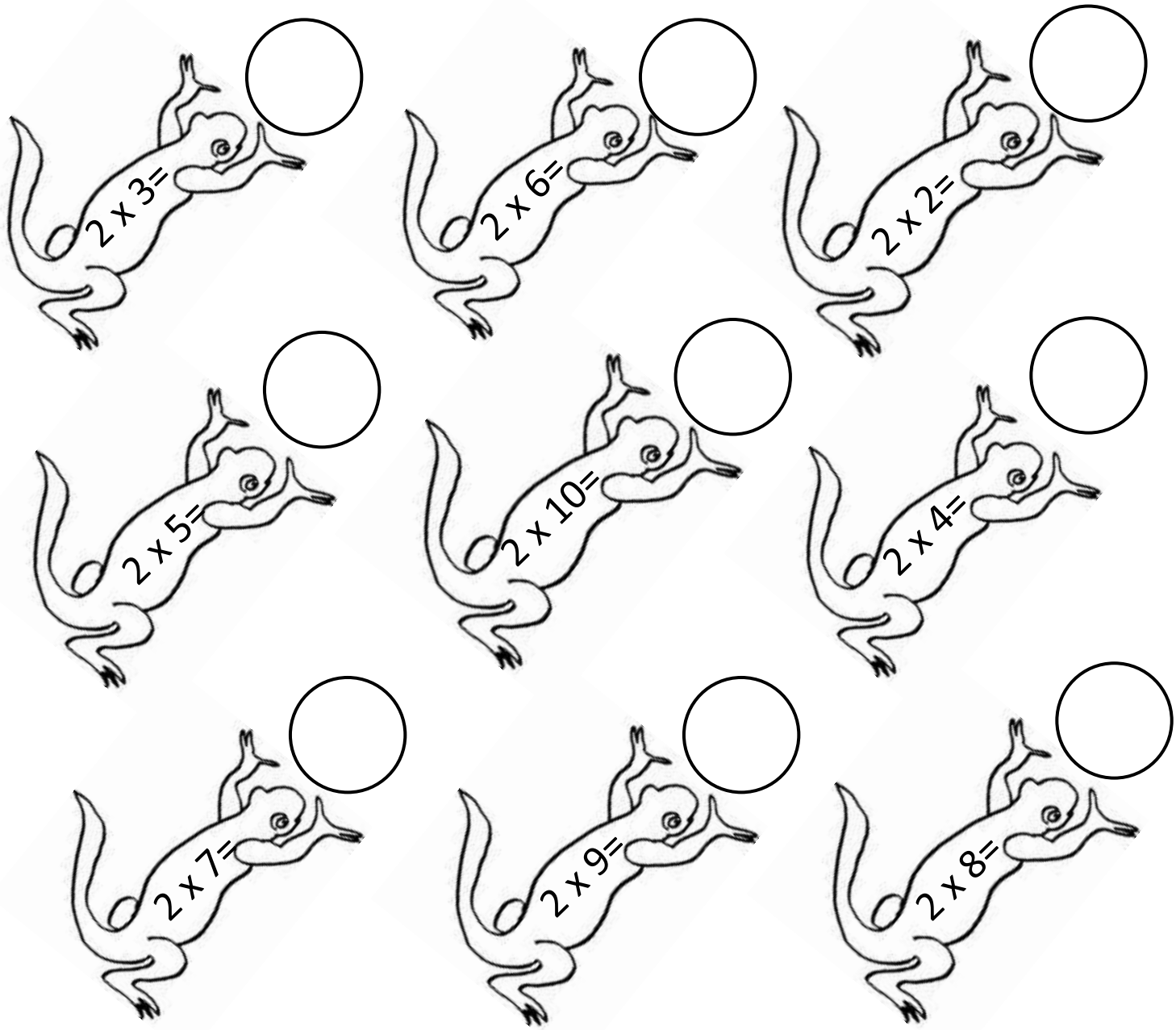

Write in the answers to each multiplication fact in Sally the Shape Salamander's ball.

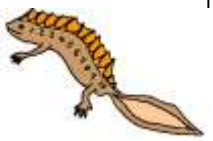

Newton the Number Newt says "The answers in the 2 times table are all even." Is he right?

Free Math sheets, Math games and Math help
MATH-SALAMANDERS.COM

Name Date

2 TIMES TABLE - SALAMANDER SHEET 1 ANSWERS

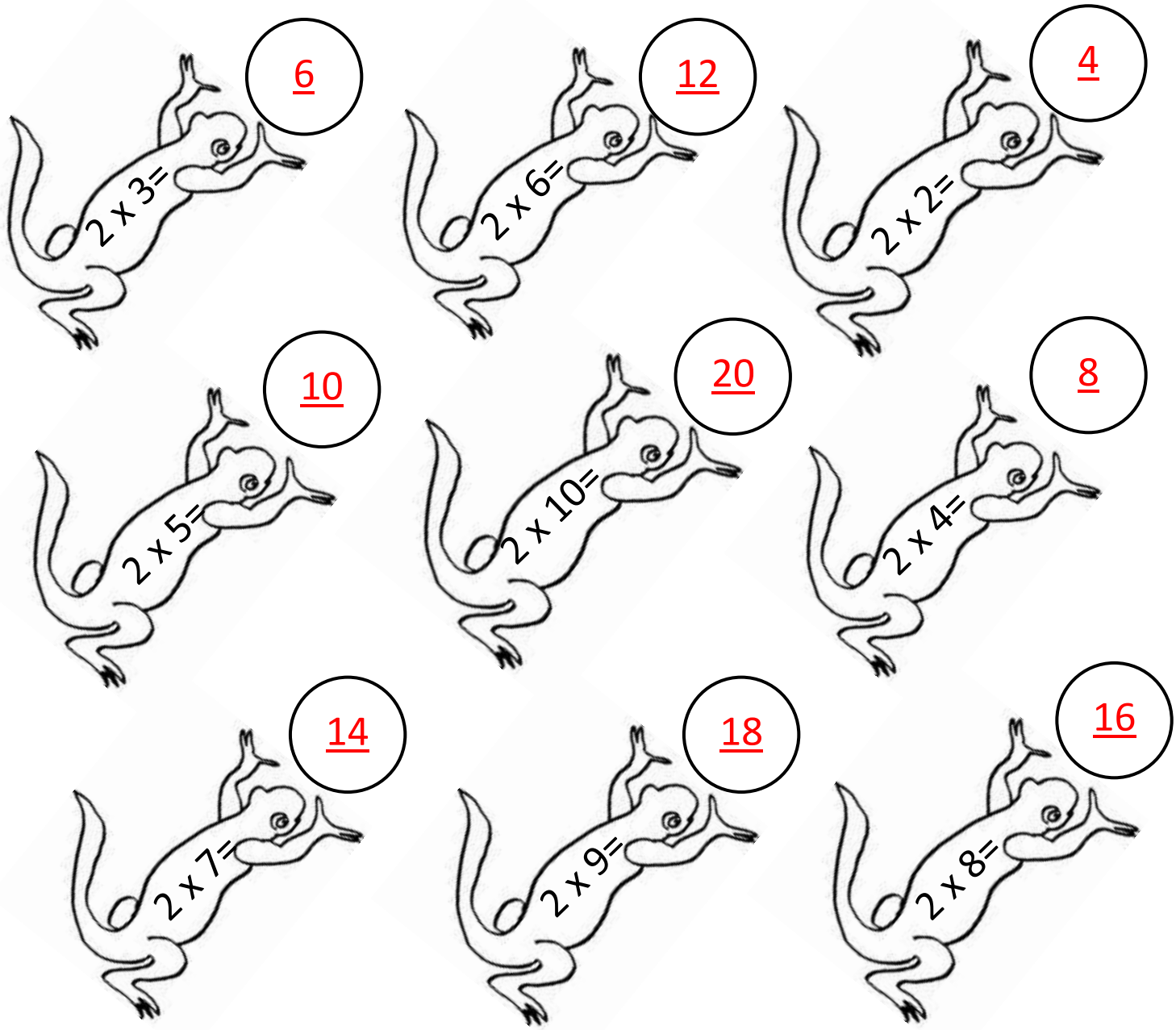

Write in the answers to each multiplication fact in Sally the Shape Salamander's ball.

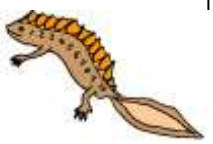

Newton the Number Newt says "The answers in the 2 times table are all even." Is he right? Yes

Free Math sheets, Math games and Math help
MATH-SALAMANDERS.COM