Name Date

4 TIMES TABLE - FROG SHEET 1

Write in the answers to these multiplication facts in the bubbles.
Can you find pairs bubbles with a difference of 12?

4 x 4 =

7 x 4 =

2 x 4 =

5 x 4 =

4 x 10 =

6 x 4 =

9 x 4 =

4 x 7 =

1 x 4 =

10 x 4 =

4 x 5 =

4 x 8 =

Name Date

4 TIMES TABLE - FROG SHEET 1 ANSWERS

Write in the answers to these multiplication facts in the bubbles.

Can you find pairs bubbles with a difference of 12? 40 & 28; 36 & 24; 32 & 20; 28 & 16; 24 & 12; 20 & 8; 16 & 4

4 x 4 = 16

7 x 4 = 28

2 x 4 = 8

5 x 4 = 20

4 x 10 = 40

6 x 4 = 24

9 x 4 = 36

4 x 7 = 28

1 x 4 = 4

10 x 4 = 40

4 x 5 = 20

4 x 8 = 32

Free Math sheets, Math games and Math help
MATH-SALAMANDERS.COM