Name Date

# 6 TIMES TABLE - CARS SHEET 1

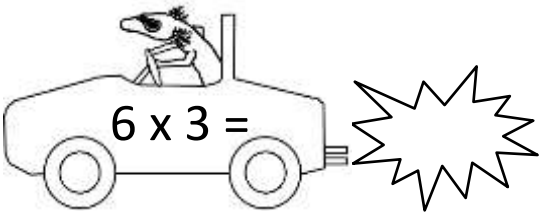

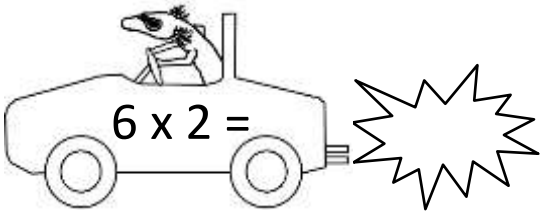

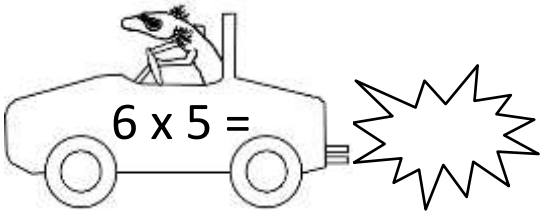

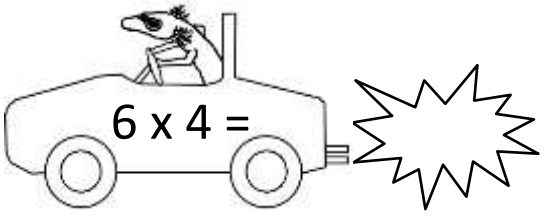

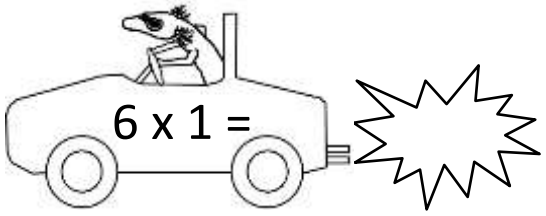

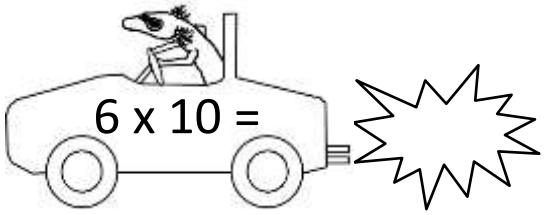

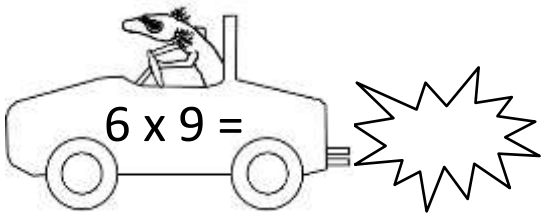

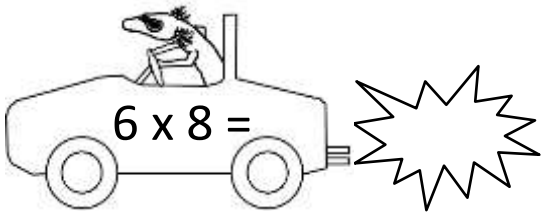

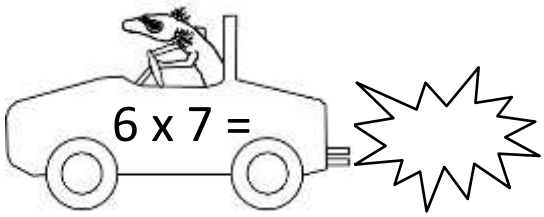

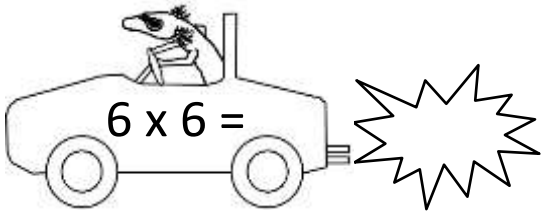

*Write the answers to these multiplication facts in the smoke clouds.*
*Shade the smoke clouds between 20 and 40 orange.*

Free Math sheets, Math games and Math help
MATH-SALAMANDERS.COM

Name Date

# 6 TIMES TABLE - CARS SHEET 1 ANSWERS

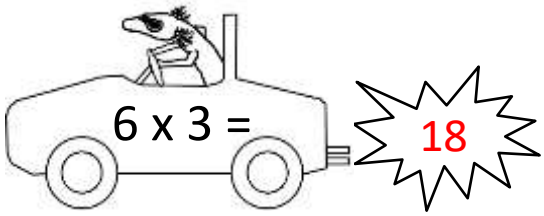

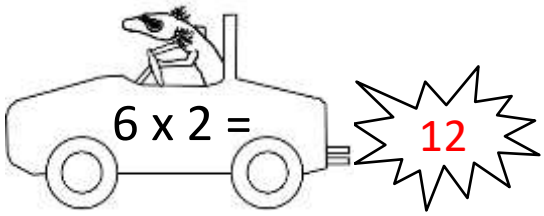

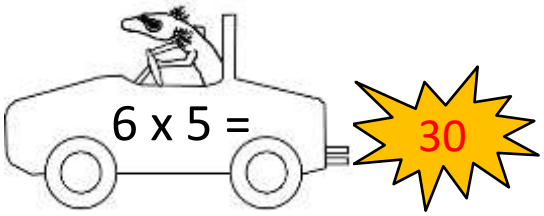

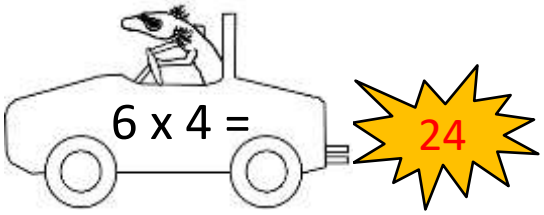

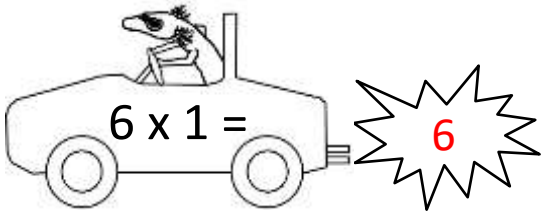

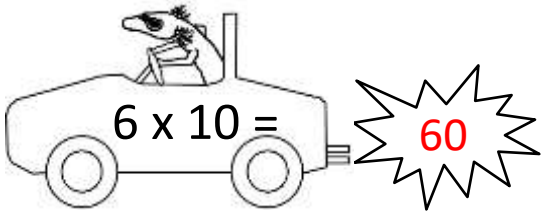

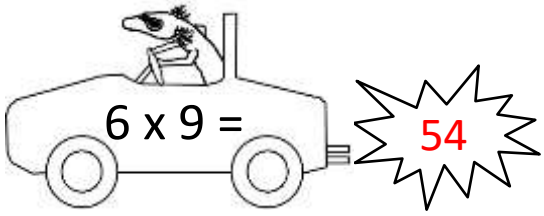

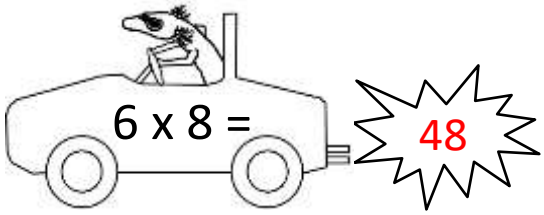

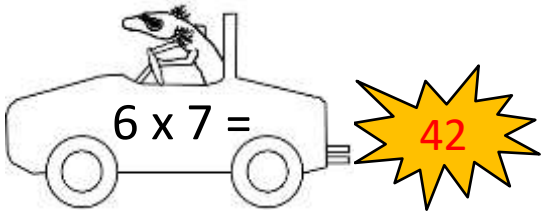

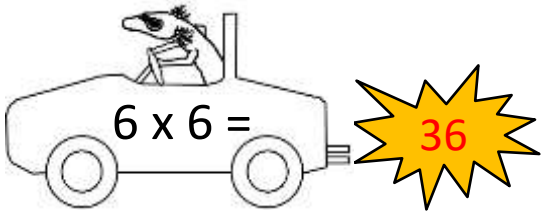

*Write the answers to these multiplication facts in the smoke clouds.*
*Shade the smoke clouds between 20 and 40 orange.*

Free Math sheets, Math games and Math help
MATH-SALAMANDERS.COM