



Name

Date



6 TIMES TABLE - SALAMANDER SHEET 2 (x and ÷)

Write in the answers to each multiplication or division fact in Sally Salamander's ball.



Shade the odd answers green and the even answers yellow.







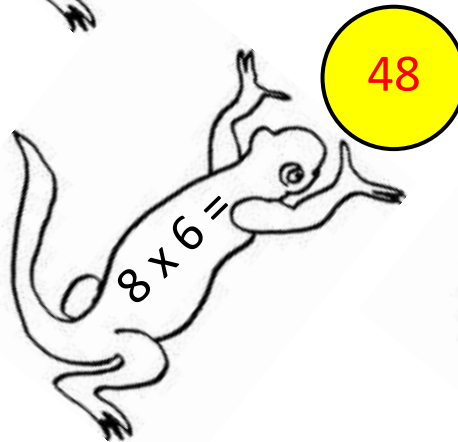



Name

Date



6 TIMES TABLE - SALAMANDER SHEET 2 ANSWERS

Write in the answers to each multiplication or division fact in Sally Salamander's ball.



Shade the odd answers green and the even answers yellow.

