Name Date

7 TIMES TABLE - SALAMANDER SHEET 2 (x and ÷)

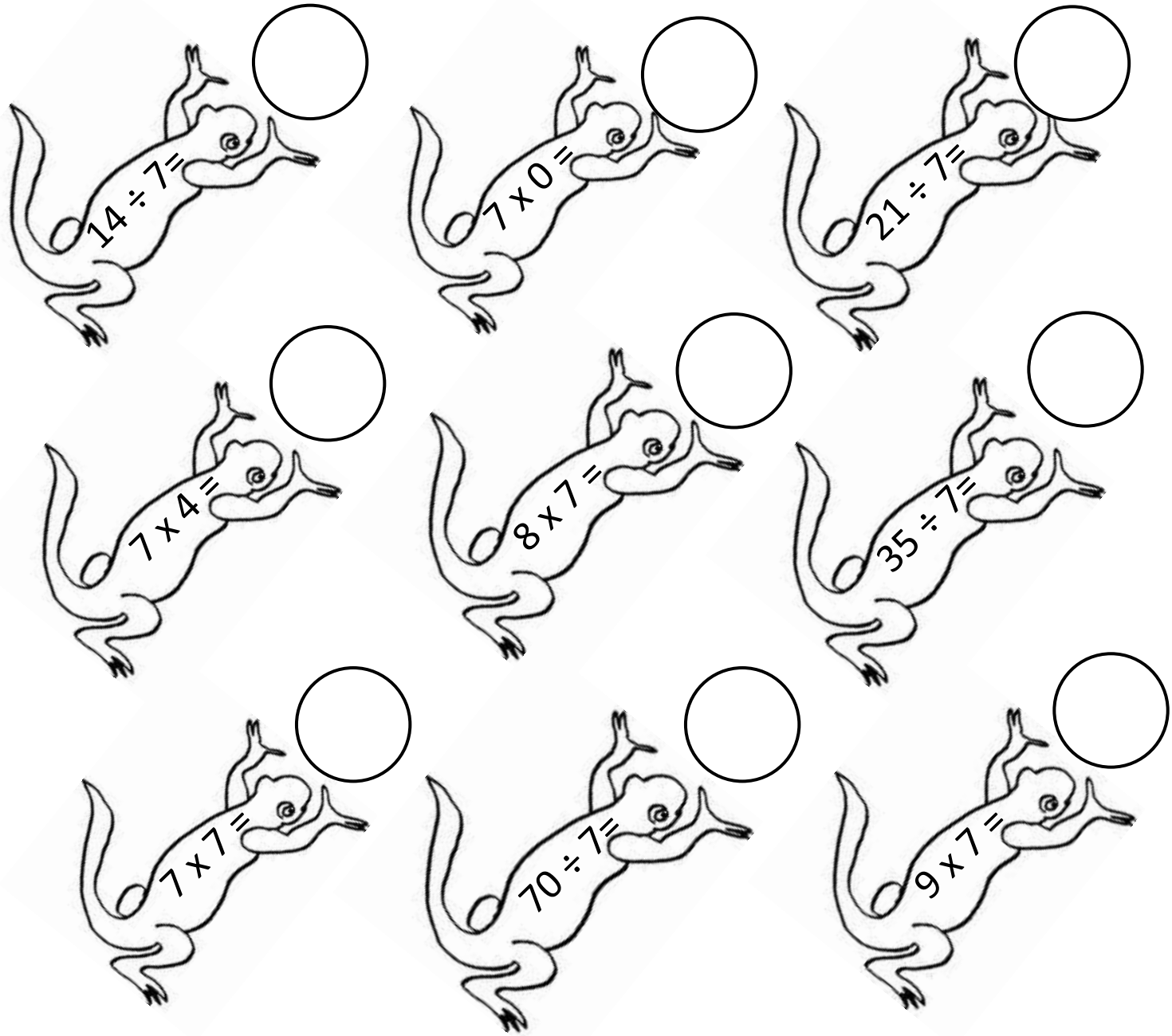

Write in the answers to each multiplication or division fact in Sally Salamander's ball.

Shade the odd answers green and the even answers yellow.

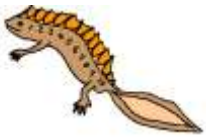

What do you notice?

Free Math sheets, Math games and Math help
MATH-SALAMANDERS.COM

Name Date

7 TIMES TABLE - SALAMANDER SHEET 2 ANSWERS

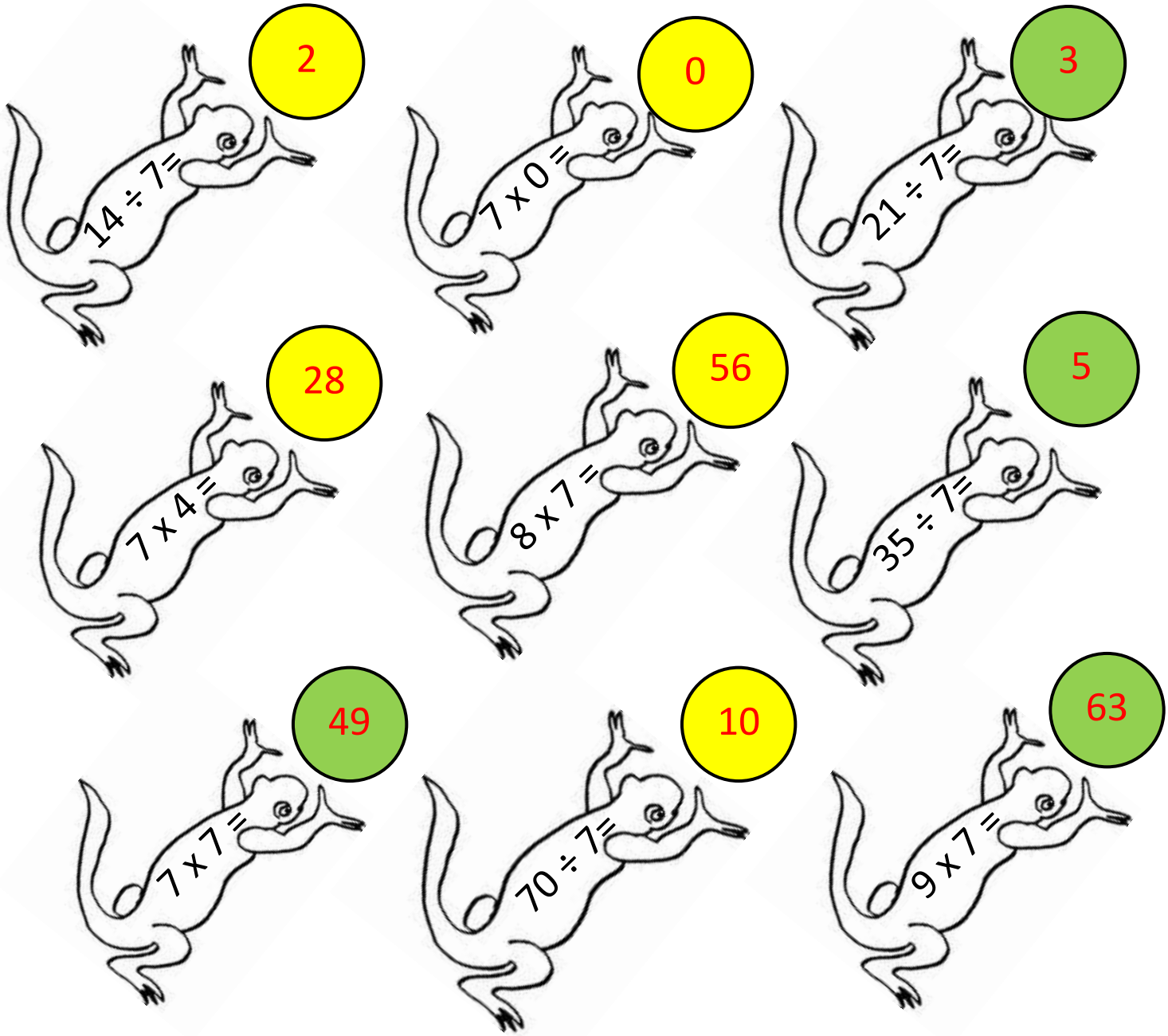

Write in the answers to each multiplication or division fact in Sally Salamander's ball.

Shade the odd answers green and the even answers yellow.

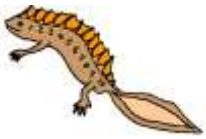

What do you notice?

Free Math sheets, Math games and Math help
MATH-SALAMANDERS.COM