Name Date

8 TIMES TABLE - FROG SHEET 2 (x and ÷)

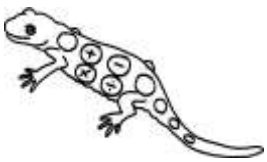

Write in the answers to these multiplication and division facts in the bubbles.
Shade the lily pads with odd answers orange and even answers yellow.

8 x 6 =

32 ÷ 8=

16 ÷ 8=

3 x 8 =

0 ÷ 8 =

5 x 8 =

8 ÷ 8 =

80 ÷ 8=

8 x 4 =

8 x 9 =

56 ÷ 8=

40 ÷ 8=

Free Math sheets, Math games and Math help
MATH-SALAMANDERS.COM

Name Date

8 TIMES TABLE - FROG SHEET 2 ANSWERS

Write in the answers to these multiplication and division facts in the bubbles.
Shade the lily pads with odd answers orange and even answers yellow.

8 x 6 = 48	32 ÷ 8= 4	16 ÷ 8= 2
3 x 8 = 24	0 ÷ 8 = 0	5 x 8 = 40
8 ÷ 8 = 1	80 ÷ 8= 10	8 x 4 = 32
8 x 9 = 72	56 ÷ 8= 7	40 ÷ 8= 5

Free Math sheets, Math games and Math help
MATH-SALAMANDERS.COM