Name Date

9 TIMES TABLE - FROG SHEET 2 (x and ÷)

Write in the answers to these multiplication and division facts in the bubbles.
Shade the lily pads with odd answers orange and even answers yellow.

9 x 6 =

27 ÷ 9=

18 ÷ 9=

3 x 9 =

0 ÷ 9 =

8 x 9 =

9 ÷ 9 =

90 ÷ 9=

9 x 4 =

9 x 9 =

54 ÷ 9=

72 ÷ 9=

Free Math sheets, Math games and Math help
MATH-SALAMANDERS.COM

Name Date

9 TIMES TABLE - FROG SHEET 2 ANSWERS

Write in the answers to these multiplication and division facts in the bubbles.
Shade the lily pads with odd answers orange and even answers yellow.

9 x 6 = 54	27 ÷ 9= 3	18 ÷ 9= 2
3 x 9 = 27	0 ÷ 9 = 0	8 x 9 = 72
9 ÷ 9 = 1	90 ÷ 9= 10	9 x 4 = 36
9 x 9 = 81	54 ÷ 9= 6	72 ÷ 9= 8

Free Math sheets, Math games and Math help
MATH-SALAMANDERS.COM